《中文笔笔顺》
来自 朗朗中文-快乐识字卡
www.yes-chinese.com

Homework Due 12/13

① Complete Packet

② Reading Book (Unit 1~6)

③ MobyMax Math and iChineseReader (20min each)

姓名：_____

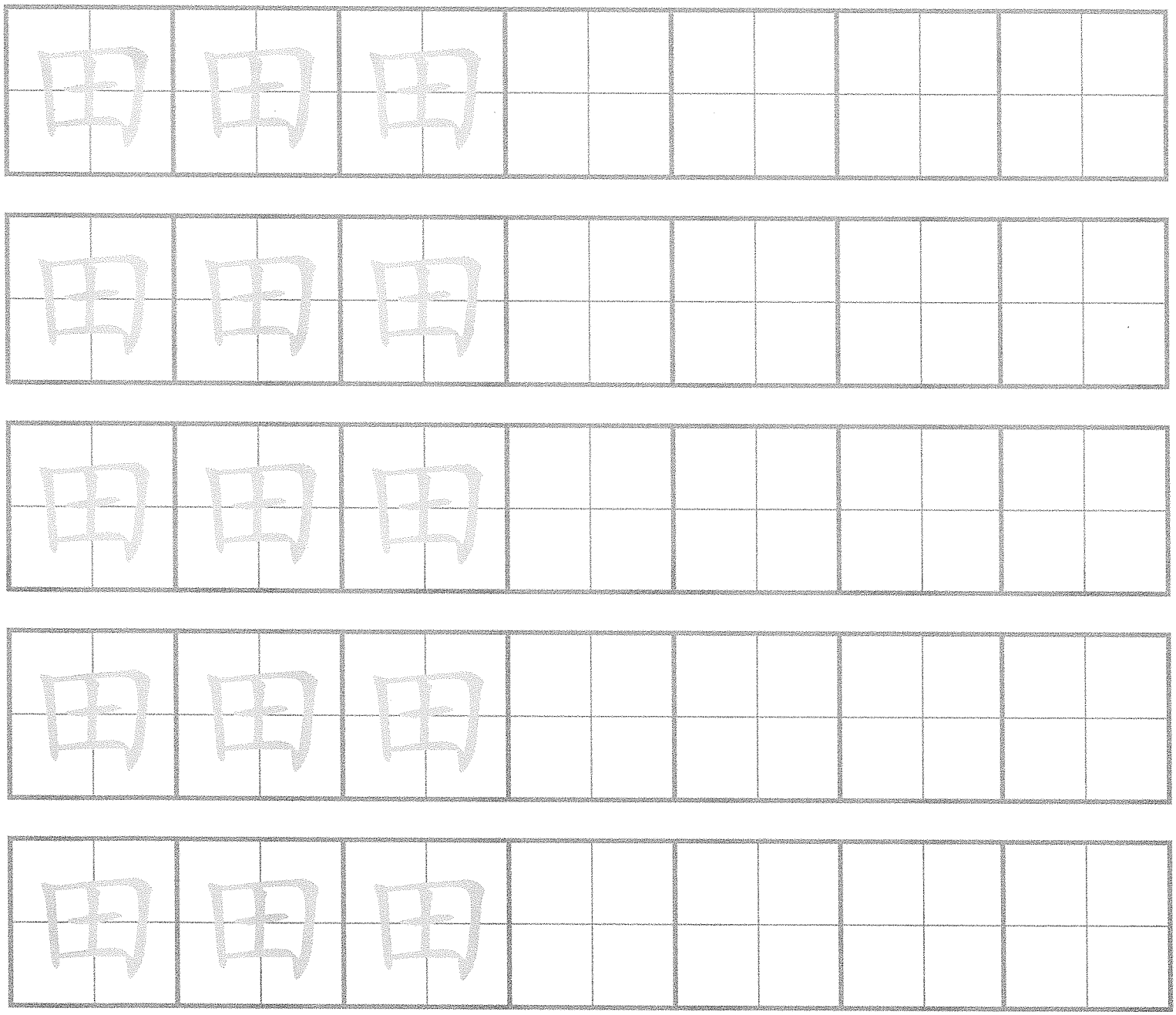

边写边读笔划名称和字音

田 田 田 田 田 tián field

1 2 3 4 5

《中文笔笔顺》
来自 朗朗中文-快乐识字卡
www.yes-chinese.com

姓名：_____

边写边读笔划名称和字音

力 力 lì strength/power

1 2

力 力 力

力 力 力

力 力 力

力 力 力

力 力 力

《中文笔笔顺》

来自 朗朗中文-快乐识字卡

www.yes-chinese.com

姓名：_____

边写边读笔划名称和字音

男	男	男	男	男	男	男	nán	man/male
1	2	3	4	5	6	7		

男		男		男							

男		男		男							

男		男		男							

男		男		男							

男		男		男							

《中文笔笔顺》

来自 朗朗中文-快乐识字卡

www.yes-chinese.com

姓名：_____

边写边读笔划名称和字音

女 女 女

1 2 3

nǚ woman/female

女 女 女

女 女 女

女 女 女

女 女 女

女 女 女

《中文笔笔顺》

来自 朗朗中文-快乐识字卡

www.yes-chinese.com

姓名：_____

边写边读笔划名称和字音

雨 雨 雨 雨 雨 雨 雨 雨 yǔ rain

1 2 3 4 5 6 7 8

雨 雨 雨

雨 雨 雨

雨 雨 雨

雨 雨 雨

雨 雨 雨

《中文笔笔顺》

来自 朗朗中文-快乐识字卡

www.yes-chinese.com

姓名：_____

边写边读笔划名称和字音

土 土 土 tǔ dirt

1 2 3

土 土 土

土 土 土

土 土 土

土 土 土

土 土 土

Name _____ Date _____

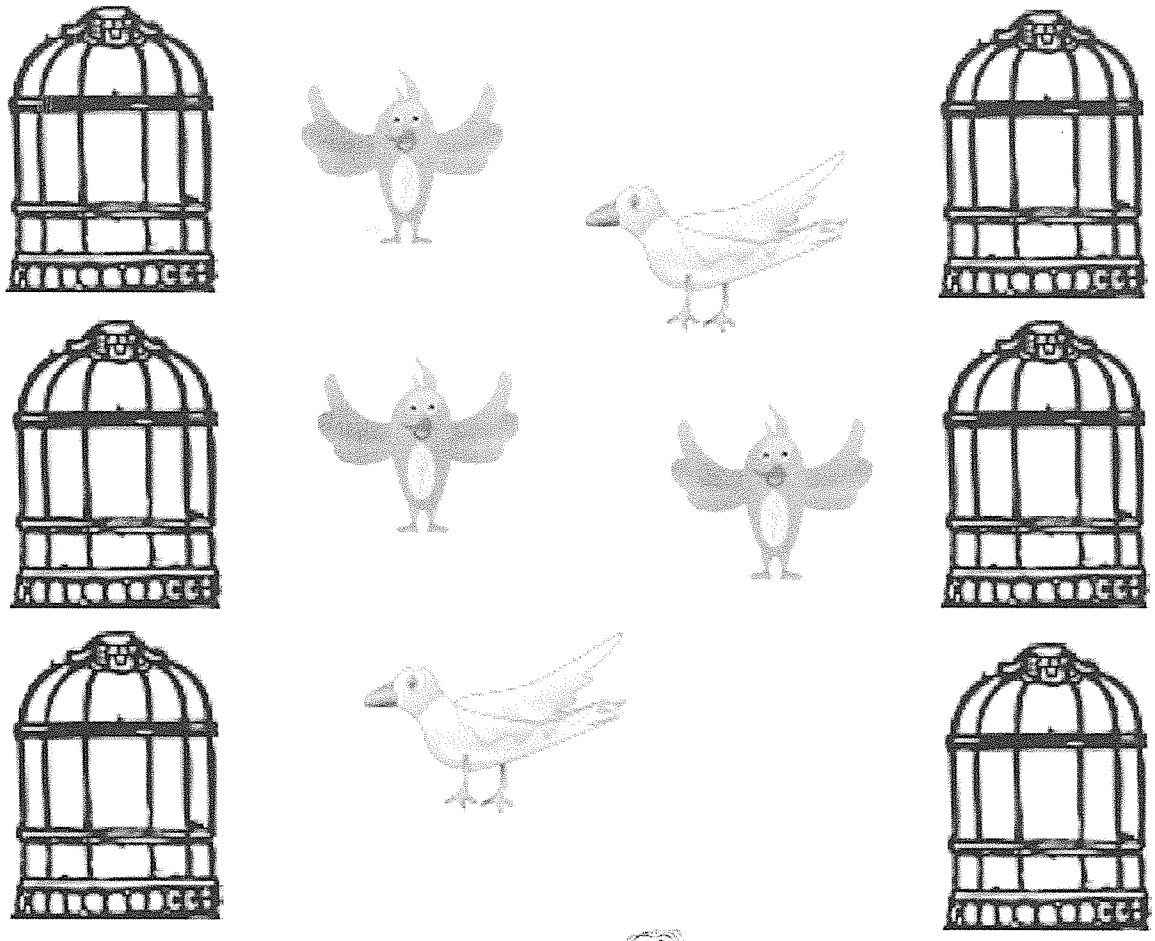

Draw another bird so there are the same number of birds as bird cages.

On the back of your paper, draw 5 dogs 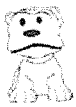 .

Draw dog houses 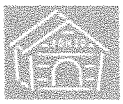 so there are *fewer* dog houses 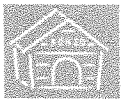 than dogs 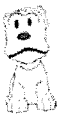 .

Draw bones 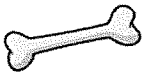 so there are the *same* number of bones as dogs 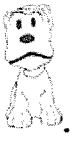 .

© 2015 Great Minds. eureka-math.org
GK-M3-TE-1.3.0-06.2015

This work is licensed under a Creative Commons Attribution-NonCommercial-ShareAlike 3.0 Unported License.

☆ — Must do O — Optional

Name _____ Date _____

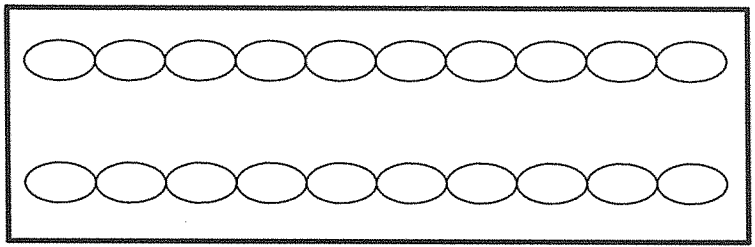

☆ On the first chain, color the first 3 beads blue.
☆ On the next chain, color more than 3 beads red.
☆ How many beads did you color red? Write the number in the box.

☆ _____ red beads is more than 3.

O On the first chain, color the first 5 beads green.
O On the next chain, color fewer than 5 beads yellow.
O How many beads did you color yellow? Write the number in the box.

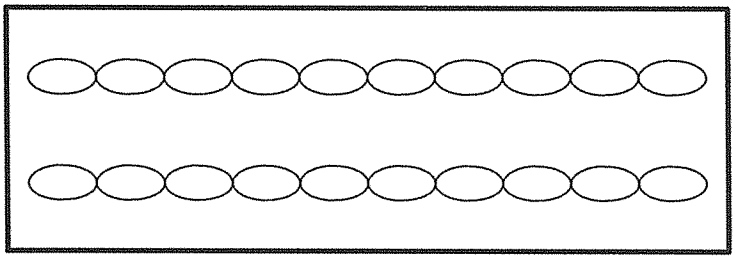

O _____ yellow beads is fewer than 5.

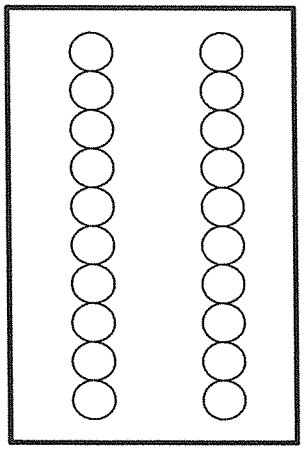

O Color 2 beads brown in the first column.

O Color more than 2 beads blue in the second column.

O How many beads did you color in the second column? Write the number in the box.

O _____ blue beads is more than 2.

© 2015 Great Minds. eureka-math.org
GK-M3-TE-1.3.0-06.2015

This work is licensed under a Creative Commons Attribution-NonCommercial-ShareAlike 3.0 Unported License.

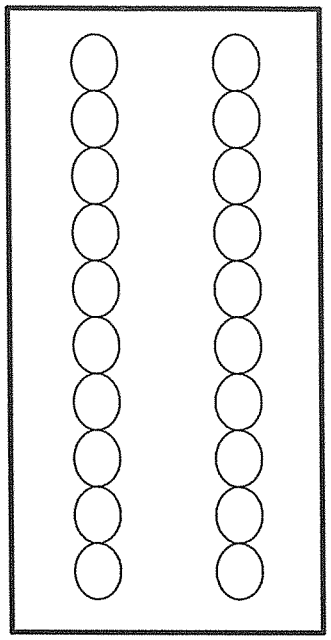

Color 9 beads red in the first column.

Color fewer than 9 beads green in the second column.

How many beads did you color in the second column? Write the number in the box.

_____ green beads is fewer than 9.

Draw a chain with more than 3 beads but fewer than 10 beads.

Draw a chain that has fewer than 10 beads but more than 4 beads.

© 2015 Great Minds. eureka-math.org
GK-M3-TE-1.3.0-06.2015

This work is licensed under a Creative Commons Attribution-NonCommercial-ShareAlike 3.0 Unported License.

Name _____ Date _____

Which has more? The 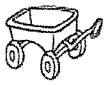 or 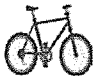 ?

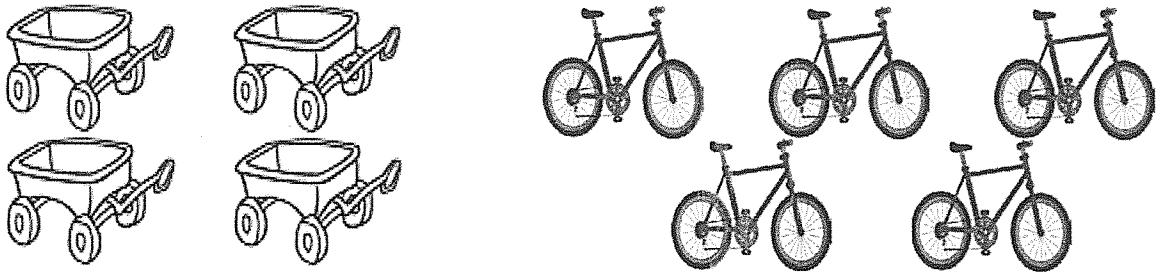

Circle the set that has more.

Which has fewer? The 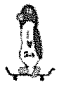 or 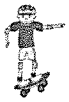 ?

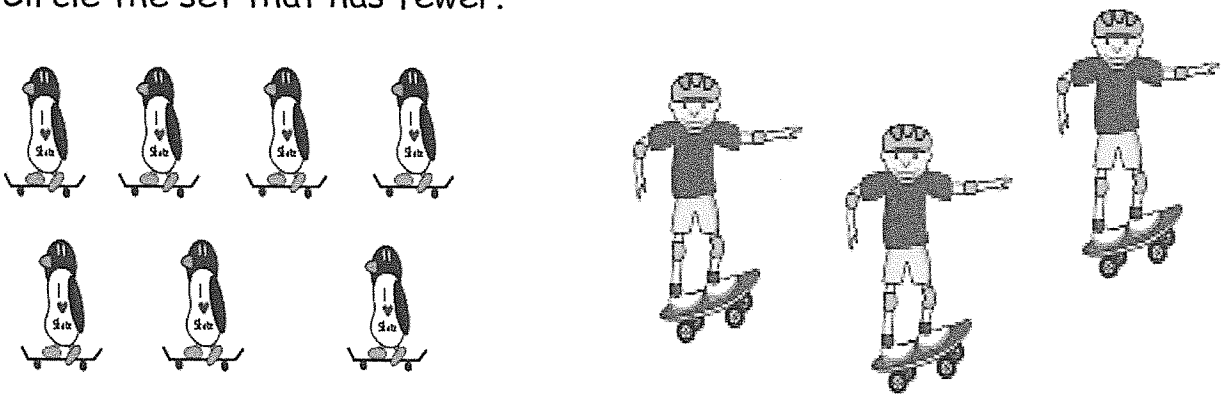

Circle the set that has fewer.

Which has fewer? The 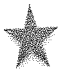 or 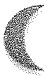 ?

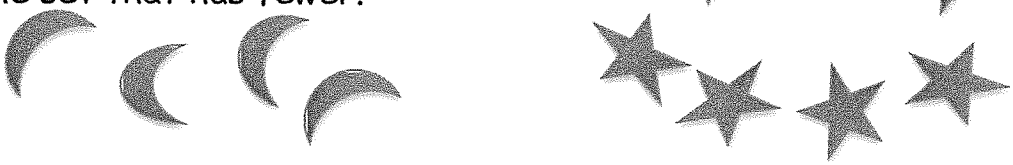

Circle the set that has fewer.

On the back of your paper, draw a set of 5 books. Draw some apples. Are there fewer apples or fewer books?

© 2015 Great Minds. eureka-math.org
GK-M3-TE-1.3.0-06.2015

This work is licensed under a Creative Commons Attribution-NonCommercial-ShareAlike 3.0 Unported License.

Name _____ Date _____

Count the birds. In the next box, draw the same number of nests as birds.

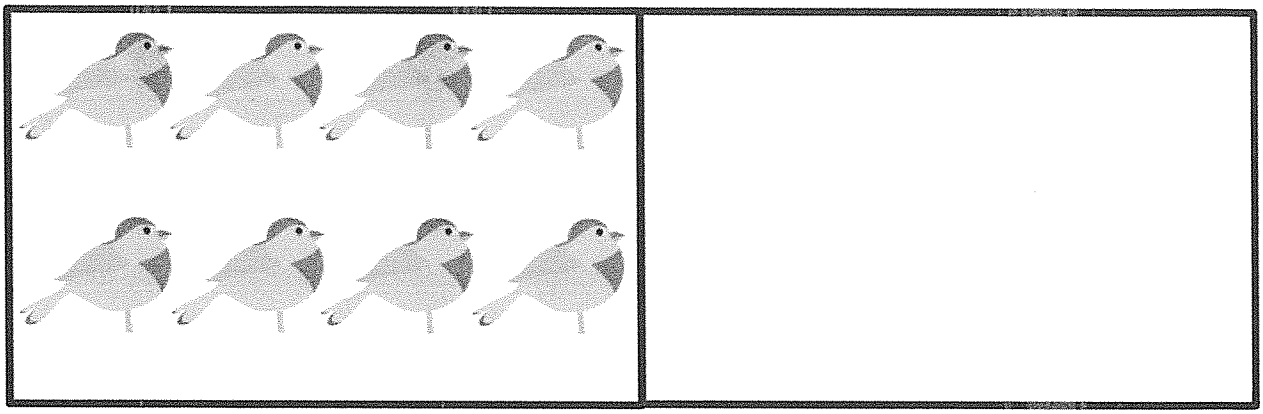

Count the houses. In the next box, draw the same number of trees as houses.

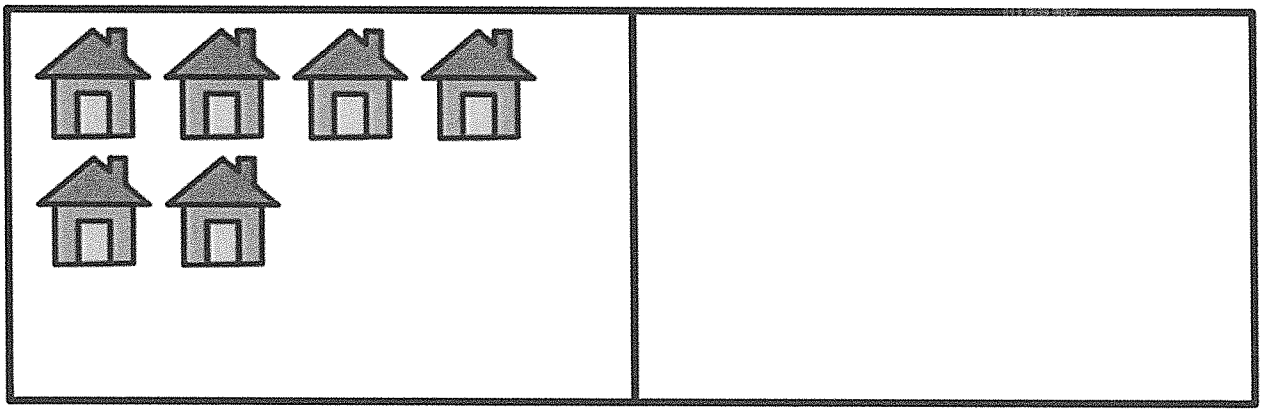

Count the monkeys. In the next box, draw the same number of bananas as monkeys.

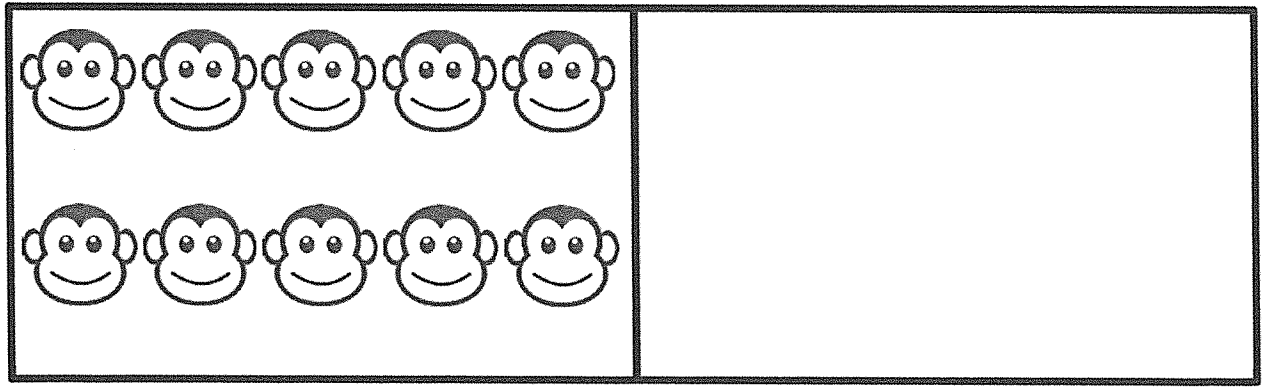

On the back of your paper, draw some pencils. Then, draw a crayon for each pencil.

© 2015 Great Minds. eureka-math.org
GK-M3-TE-1.3.0-06.2015

This work is licensed under a Creative Commons Attribution-NonCommercial-ShareAlike 3.0 Unported License.

Name _____ Date _____

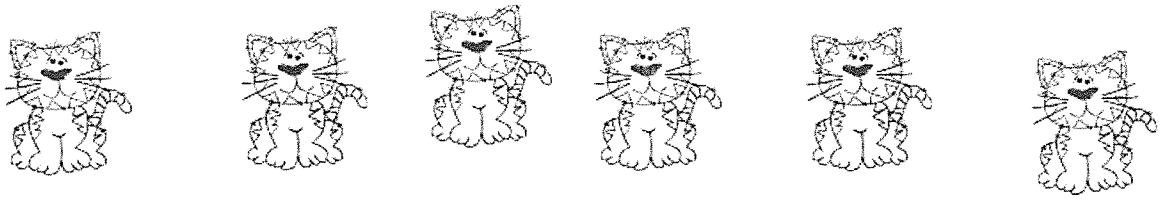

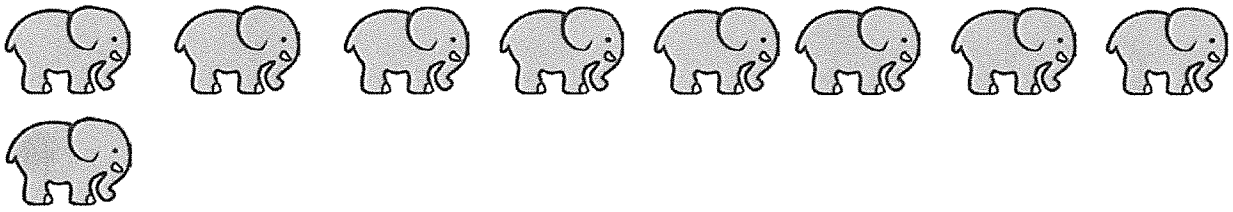

How many cats? ☐

Draw a ball for every cat and 1 more ball.

How many balls? ☐

How many elephants? ☐

Draw a peanut for every elephant and 1 more peanut.

How many peanuts? ☐

© 2015 Great Minds. eureka-math.org
GK-M3-TE-1.3.0-06.2015

This work is licensed under a Creative Commons Attribution-NonCommercial-ShareAlike 3.0 Unported License.