《中文笔笔顺》 Homework Due 12/20

来自 朗朗中文-快乐识字卡
www.yes-chinese.com

① Complete Packet

姓名：_____

② Reading Book (Unit 1~6)

③ Moby Max Math and iChineseReader (20min each)

边写边读笔划名称和字音

田 田 田 田 田 tián field

1 2 3 4 5

《中文笔笔顺》
来自 朗朗中文-快乐识字卡
www.yes-chinese.com

姓名：_____

边写边读笔划名称和字音

力 力 li strength/power

1 2

力 力 力

力 力 力

力 力 力

力 力 力

力 力 力

《中文笔笔顺》

来自 朗朗中文-快乐识字卡

www.yes-chinese.com

姓名：_____

边写边读笔划名称和字音

| 男 | 男 | 男 | 男 | 男 | 男 | 男 | nán | man/male |
|---|---|---|---|---|---|---|---|---|
| 1 | 2 | 3 | 4 | 5 | 6 | 7 | | |

| | | | | | | | | | | | |
|---|---|---|---|---|---|---|---|---|---|---|---|
| 男 | 男 | 男 | | | | | | | | | |
| | | | | | | | | | | | |

| | | | | | | | | | | | |
|---|---|---|---|---|---|---|---|---|---|---|---|
| 男 | 男 | 男 | | | | | | | | | |
| | | | | | | | | | | | |

| | | | | | | | | | | | |
|---|---|---|---|---|---|---|---|---|---|---|---|
| 男 | 男 | 男 | | | | | | | | | |
| | | | | | | | | | | | |

| | | | | | | | | | | | |
|---|---|---|---|---|---|---|---|---|---|---|---|
| 男 | 男 | 男 | | | | | | | | | |
| | | | | | | | | | | | |

| | | | | | | | | | | | |
|---|---|---|---|---|---|---|---|---|---|---|---|
| 男 | 男 | 男 | | | | | | | | | |
| | | | | | | | | | | | |

《中文笔笔顺》

来自 朗朗中文-快乐识字卡

www.yes-chinese.com

姓名：_____

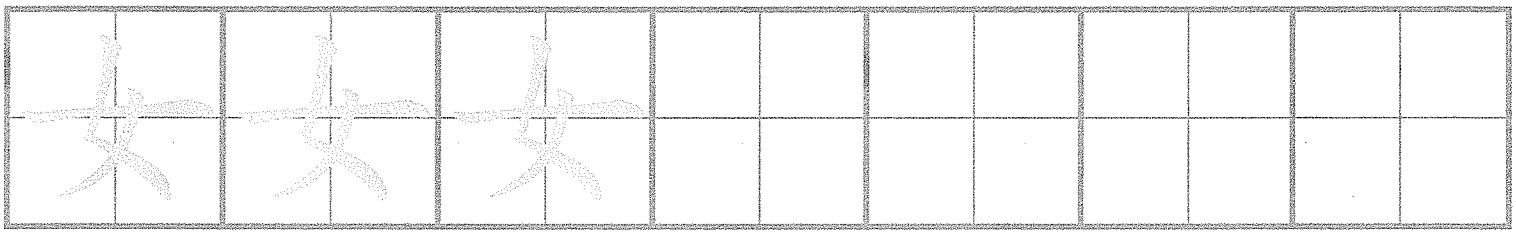

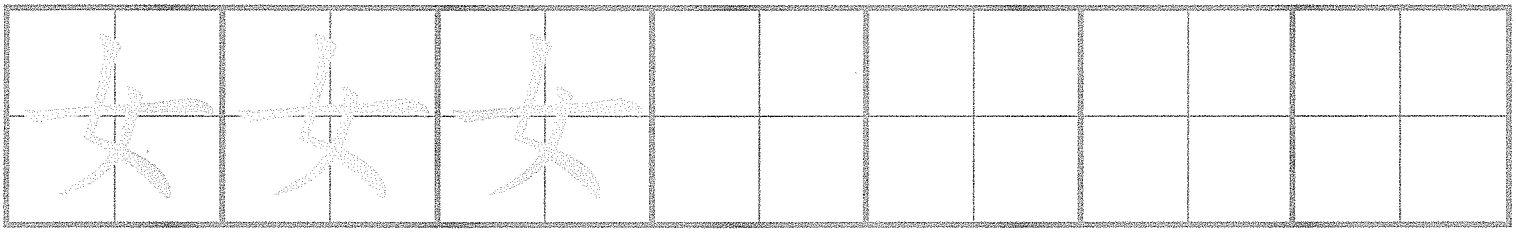

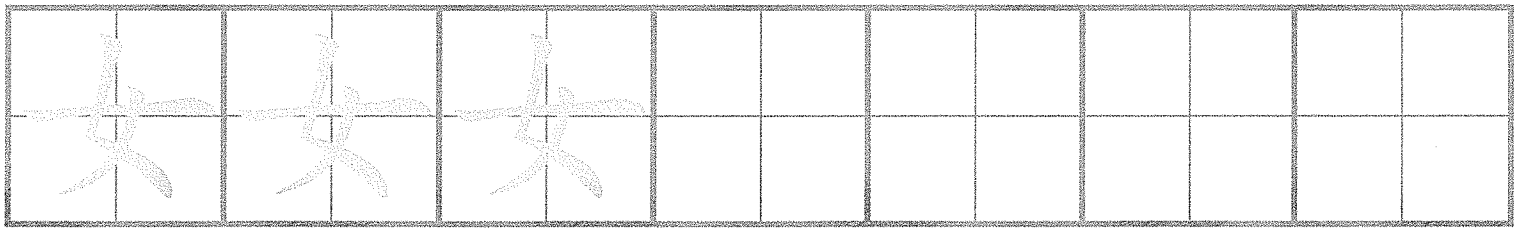

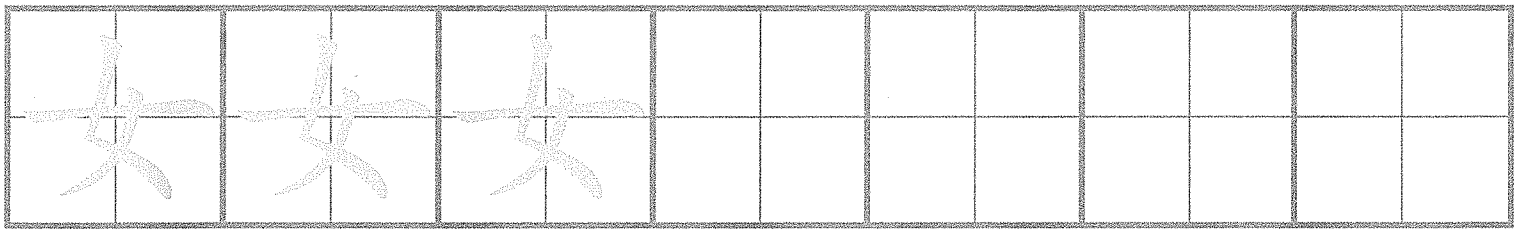

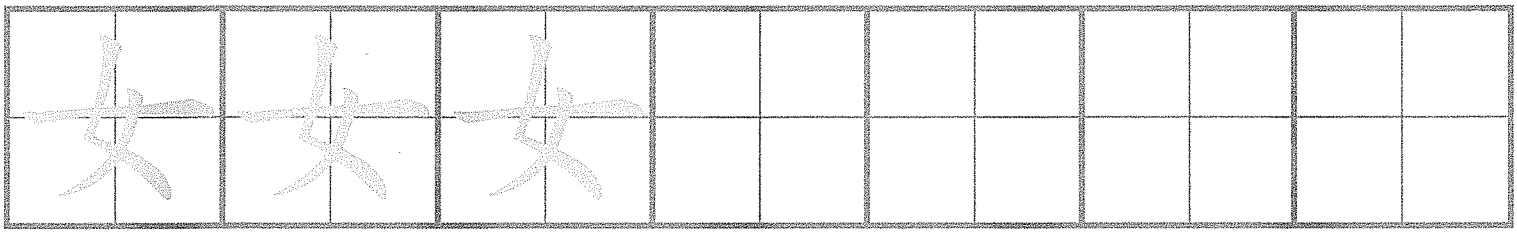

边写边读笔划名称和字音

女 女 女 nǚ woman/female

1 2 3

《中文笔笔顺》

来自 朗朗中文-快乐识字卡

www.yes-chinese.com

姓名：_____

边写边读笔划名称和字音

雨 雨 雨 雨 雨 雨 雨 雨 yǔ rain

1 2 3 4 5 6 7 8

雨 雨 雨

雨 雨 雨

雨 雨 雨

雨 雨 雨

雨 雨 雨

《中文笔笔顺》

来自 朗朗中文-快乐识字卡

www.yes-chinese.com

姓名：_____

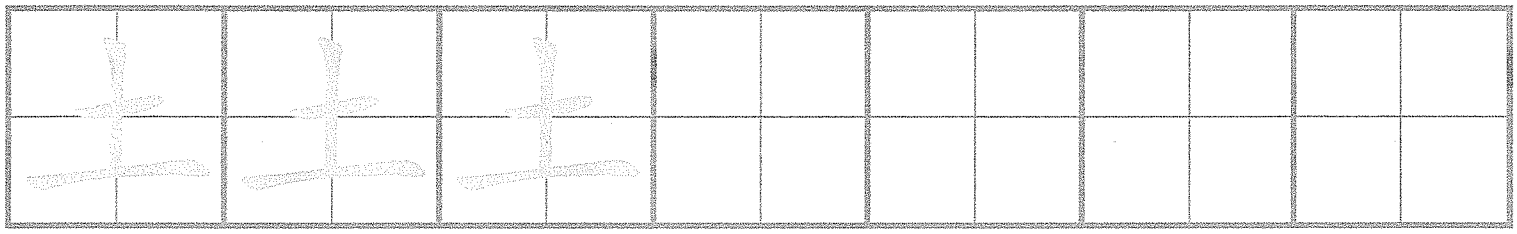

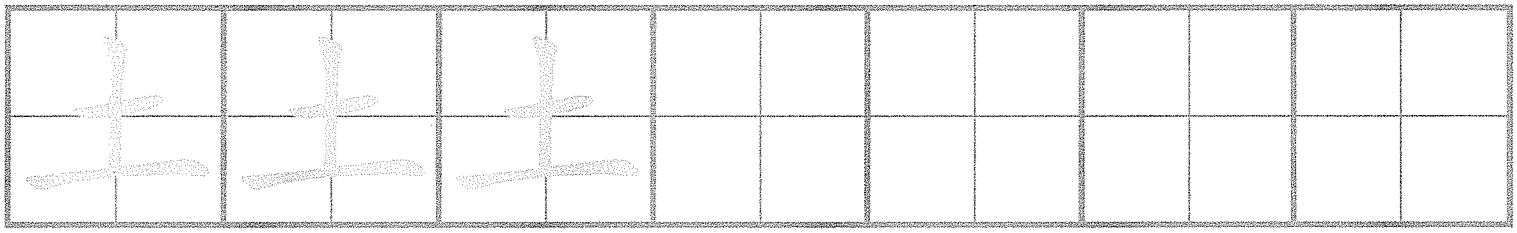

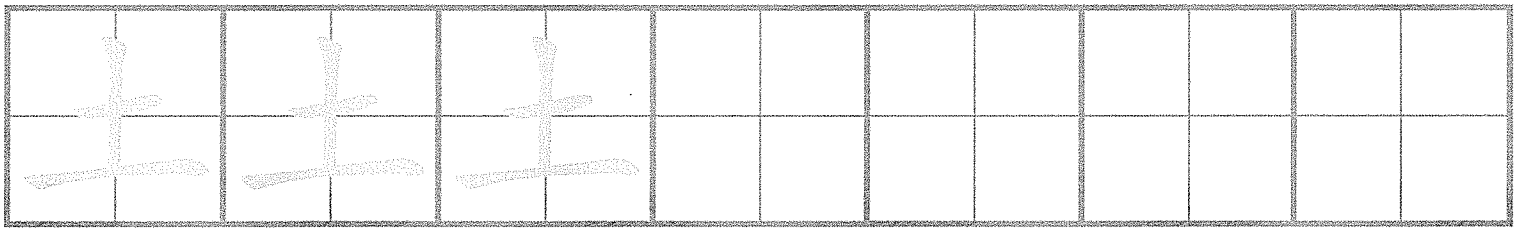

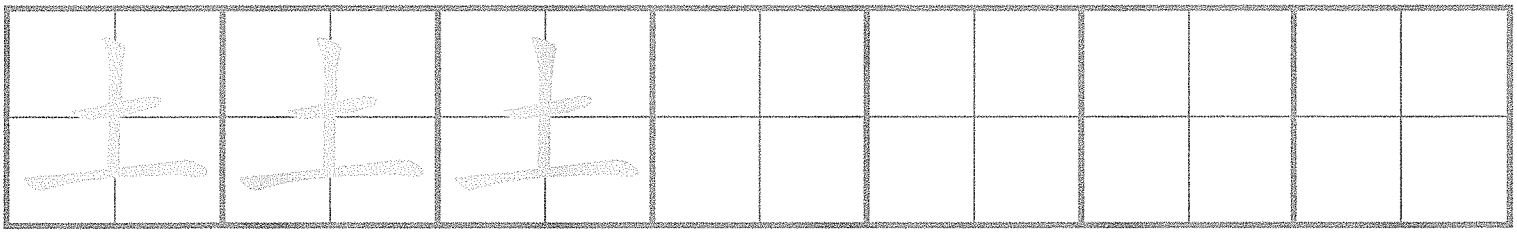

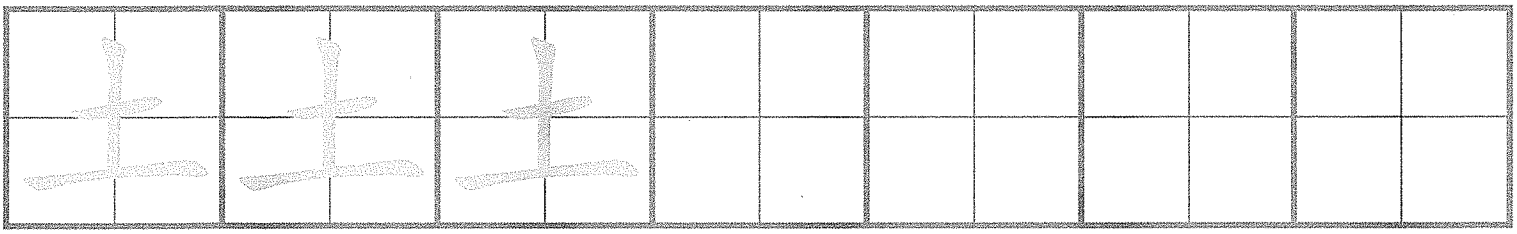

边写边读笔划名称和字音

土 土 土 tǔ dirt

1 2 3

☆ – Must do O – Optional

Name _____ Date _____

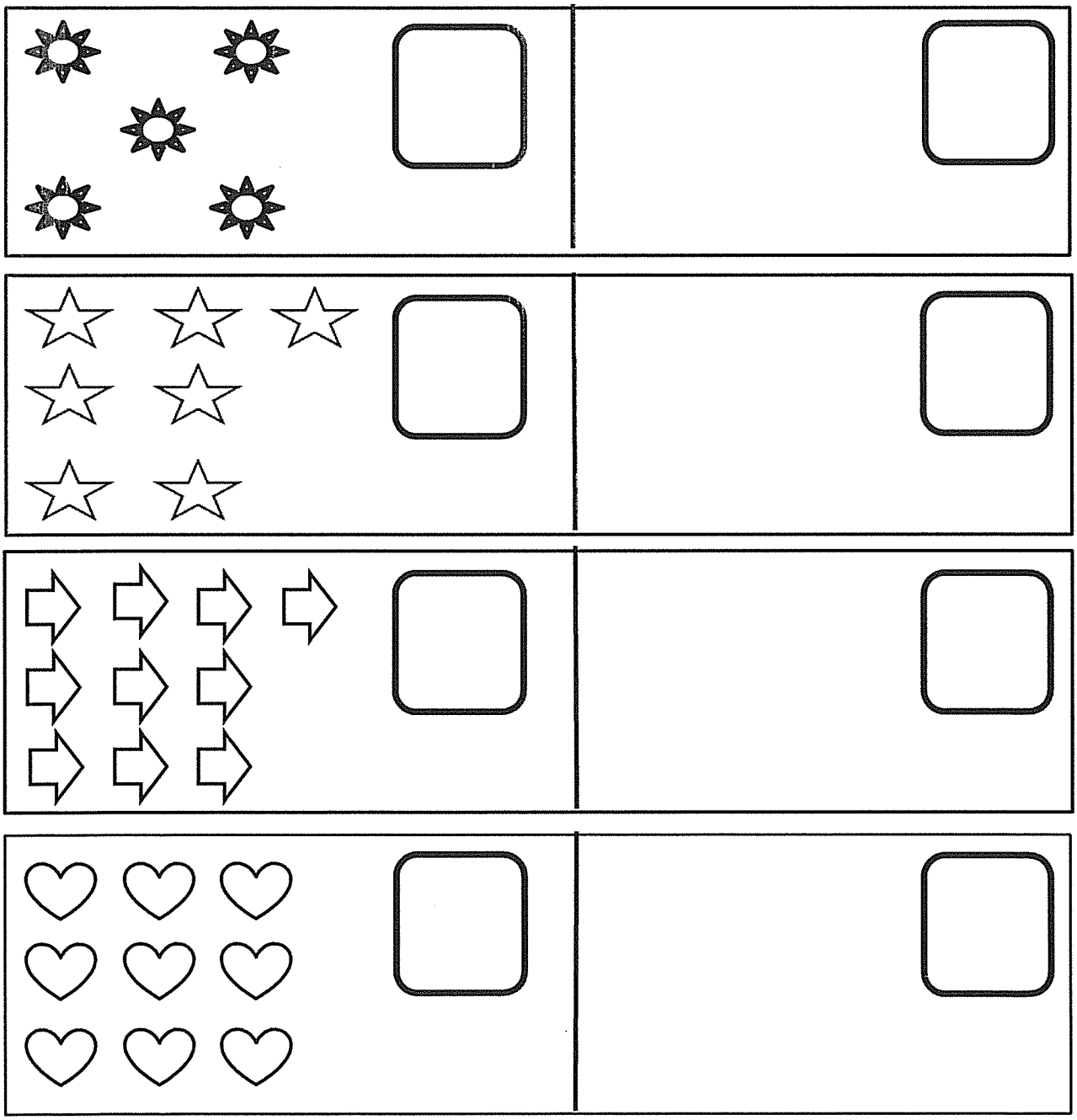

☆ Count the set of objects, and write how many in the box.

☆ Draw a set of circles that has 1 less, and write how many in the box. As you work, use your math words *less than*.

© 2015 Great Minds. eureka-math.org
GK-M3-TE-1.3.0-06.2015

This work is licensed under a Creative Commons Attribution-NonCommercial-ShareAlike 3.0 Unported License.

Name _____ Date _____

Count the objects in each line. Write how many in the box. Then, fill in the blanks below.

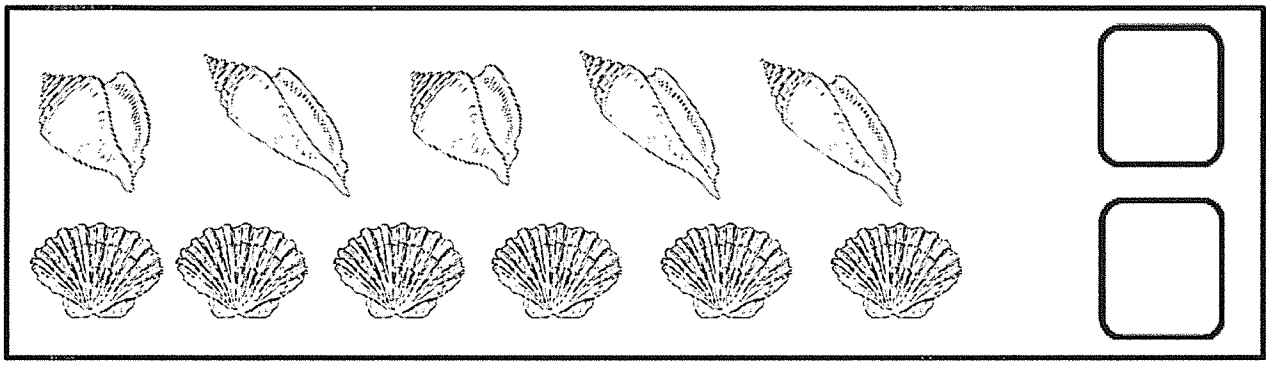

_____ is more than _____.

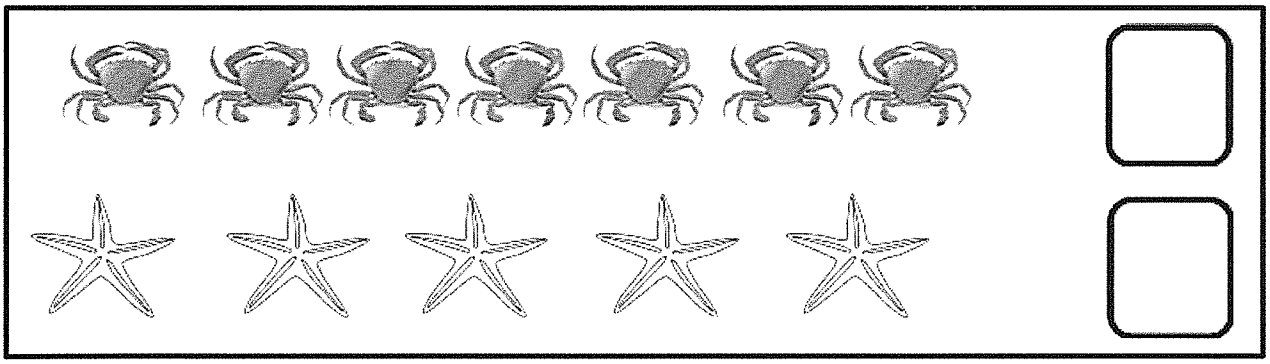

_____ is more than _____.

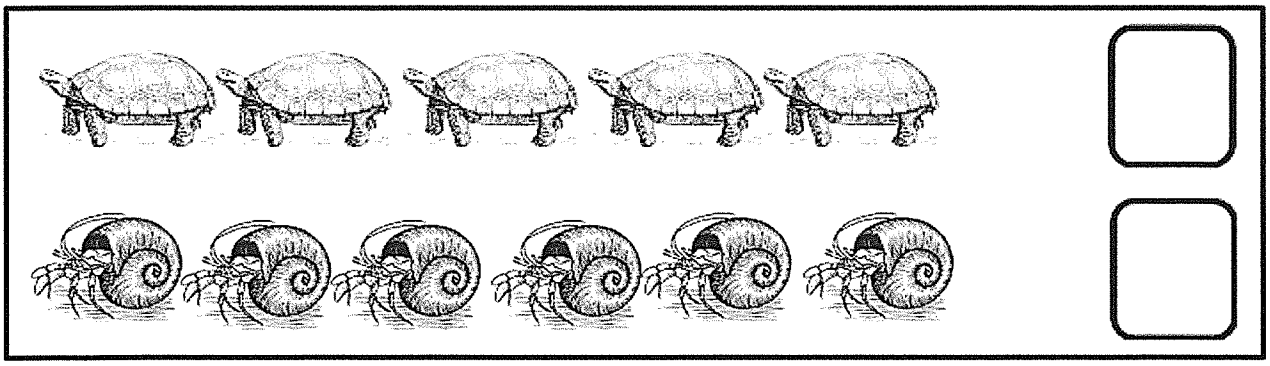

_____ is more than _____.



© 2015 Great Minds. eureka-math.org
GK-M3-TE-1.3.0-06.2015

This work is licensed under a Creative Commons Attribution-NonCommercial-ShareAlike 3.0 Unported License.

Name _____ Date _____

Count the objects in each line. Write how many in the box. Then, fill in the blanks below.

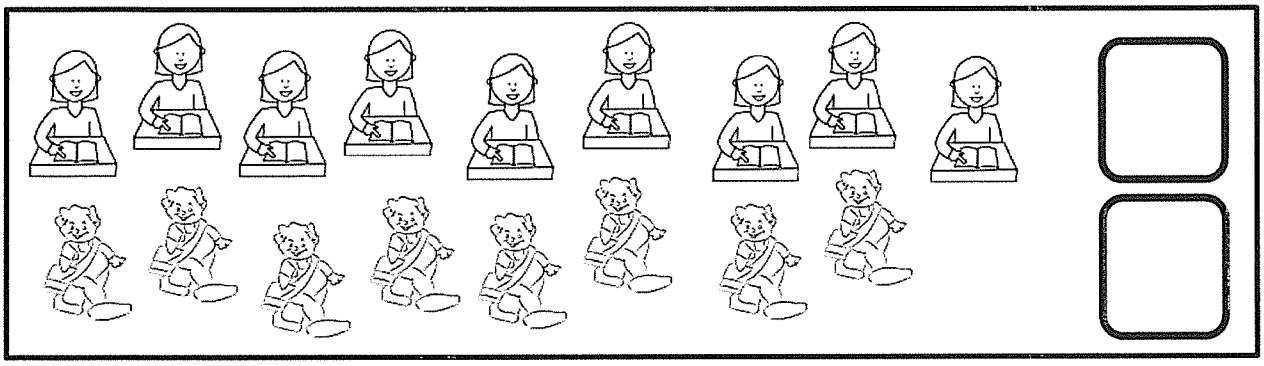

_____ is less than _____.

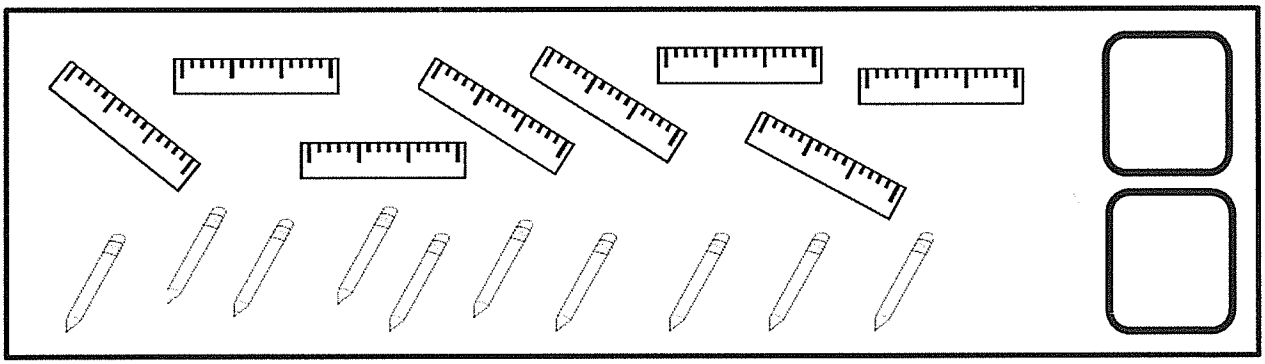

_____ is less than _____.

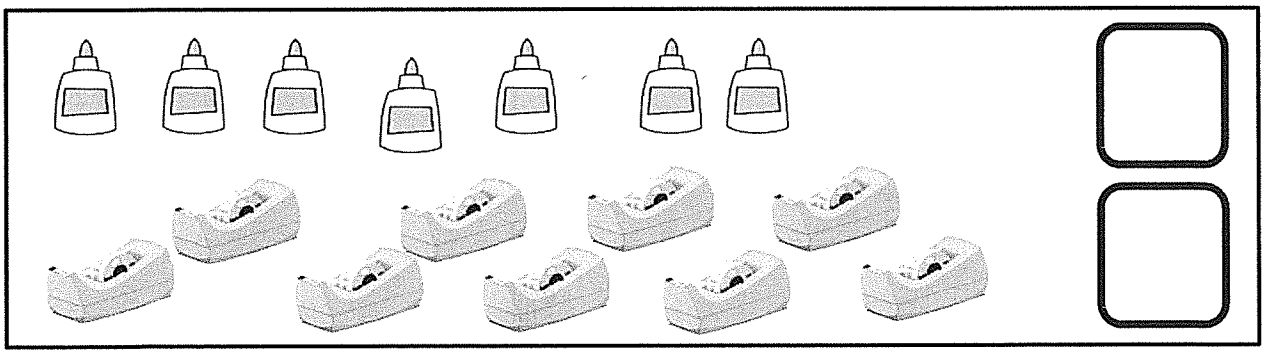

_____ is less than _____.



© 2015 Great Minds. eureka-math.org
GK-M3-TE-1.3.0-06.2015

This work is licensed under a Creative Commons Attribution-NonCommercial-ShareAlike 3.0 Unported License.

Name _____ Date _____

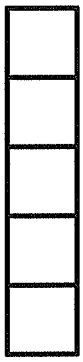

Draw a tower with more cubes.

_____ is more than _____.

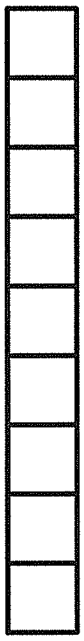

Draw a tower with fewer cubes.

_____ is more than _____.

_____ is less than _____.

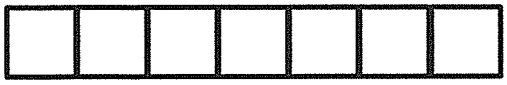

Draw a train with more cubes.

_____is more than _____.

_____is less than _____.

On the back, draw a tower. Draw another tower that has more cubes.

_____ is more than _____. _____ is less than _____.



© 2015 Great Minds. eureka-math.org
GK-M3-TE-1.3.0-06.2015

This work is licensed under a Creative Commons Attribution-NonCommercial-ShareAlike 3.0 Unported License.

Name _____ Date _____

Visualize the number in Set A and Set B. Write the number in the sentences.

| 7 | 4 |
|---|---|
| Set A | Set B |

_____ is more than _____.

_____ is less than _____.

---

| 9 | 10 |
|---|---|
| Set A | Set B |

_____ is more than _____.

_____ is less than _____.



© 2015 Great Minds. eureka-math.org
GK-M3-TE-1.3.0-06.2015

This work is licensed under a Creative Commons Attribution-NonCommercial-ShareAlike 3.0 Unported License.

0

8

Set A

6

Set B

_____ is more than _____.

_____ is less than _____.

---

0

4

Set A

5

Set B

_____ is more than _____.

_____ is less than _____.

0 Ask a family member to give you 2 numbers. Write the numbers on the back, and circle the number that is more than the other.



© 2015 Great Minds. eureka-math.org
GK-M3-TE-1.3.0-06.2015

This work is licensed under a Creative Commons Attribution-NonCommercial-ShareAlike 3.0 Unported License.