《中文笔笔顺》 Homework Due 11/22

来自 朗朗中文-快乐识字卡
www.yes-chinese.com

姓名：_____

① finish packet

② complete Turkey Disguise Project

边写边读笔划名称和字音

马 马 马 mǎ horse

1 2 3

马 马 马

马 马 马

马 马 马

马 马 马

马 马 马

《中文笔笔顺》

来自 朗朗中文-快乐识字卡

www.yes-chinese.com

姓名：_____

边写边读笔划名称和字音

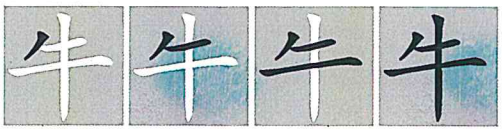

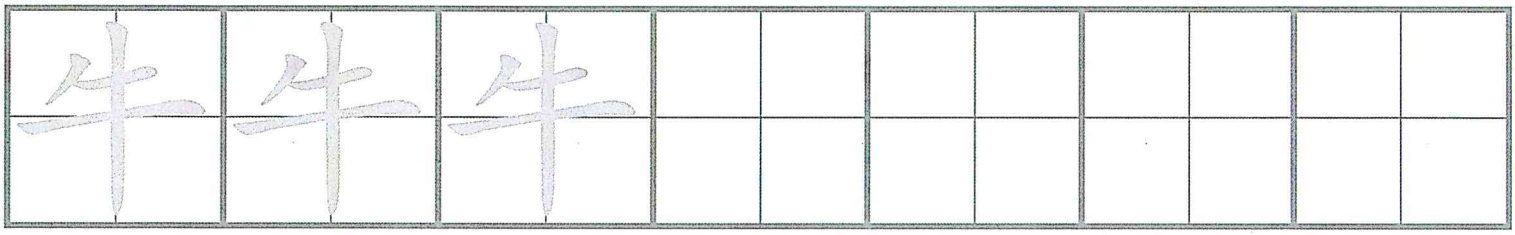

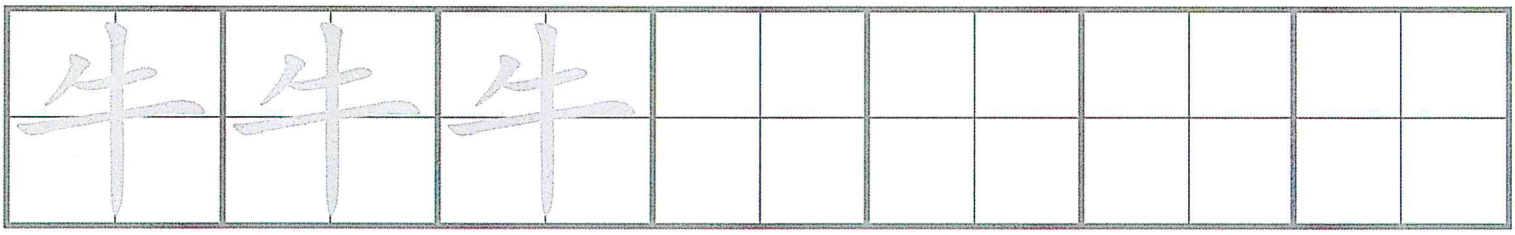

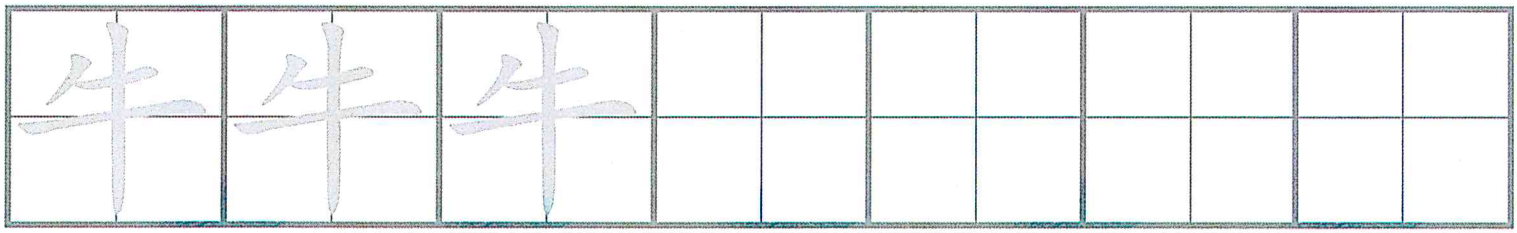

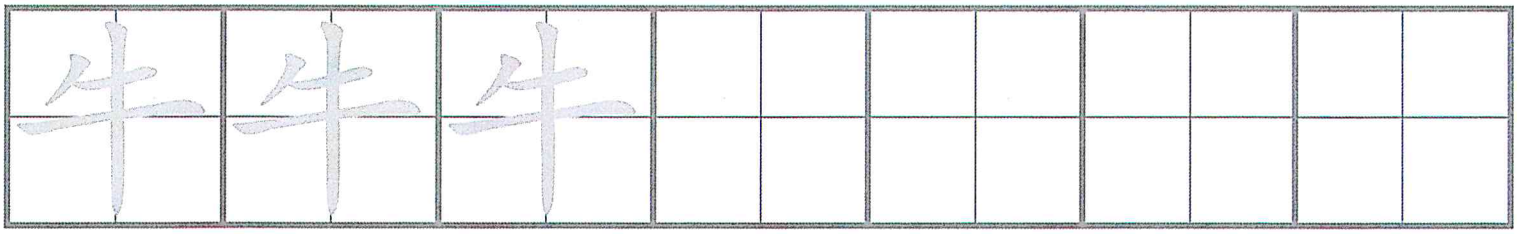

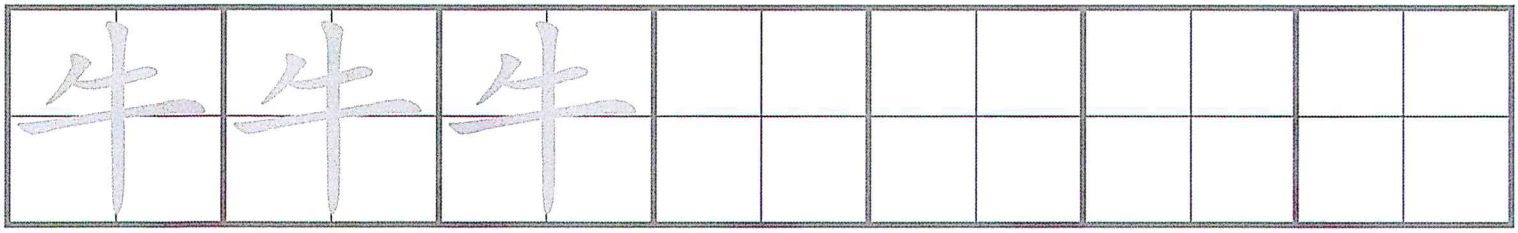

niú cow

1 2 3 4

《中文笔笔顺》

来自 朗朗中文-快乐识字卡

www.yes-chinese.com

姓名：_____

边写边读笔划名称和字音

羊	羊	羊	羊	羊	羊
1	2	3	4	5	6

yáng sheep

羊	羊	羊								

羊	羊	羊								

羊	羊	羊								

羊	羊	羊								

羊	羊	羊								

《中文笔笔顺》

来自 朗朗中文-快乐识字卡

www.yes-chinese.com

姓名：_____

边写边读笔划名称和字音

虫	虫	虫	虫	虫	虫
1	2	3	4	5	6

Chóng bug

虫	虫	虫								

虫	虫	虫								

虫	虫	虫								

虫	虫	虫								

虫	虫	虫								

《中文笔笔顺》

来自 朗朗中文-快乐识字卡

www.yes-chinese.com

姓名：_____

边写边读笔划名称和字音

鸟	鸟	鸟	鸟	鸟
1	2	3	4	5

niǎo bird

鸟	鸟	鸟								

鸟	鸟	鸟								

鸟	鸟	鸟								

鸟	鸟	鸟								

鸟	鸟	鸟								

Name _____ Date _____

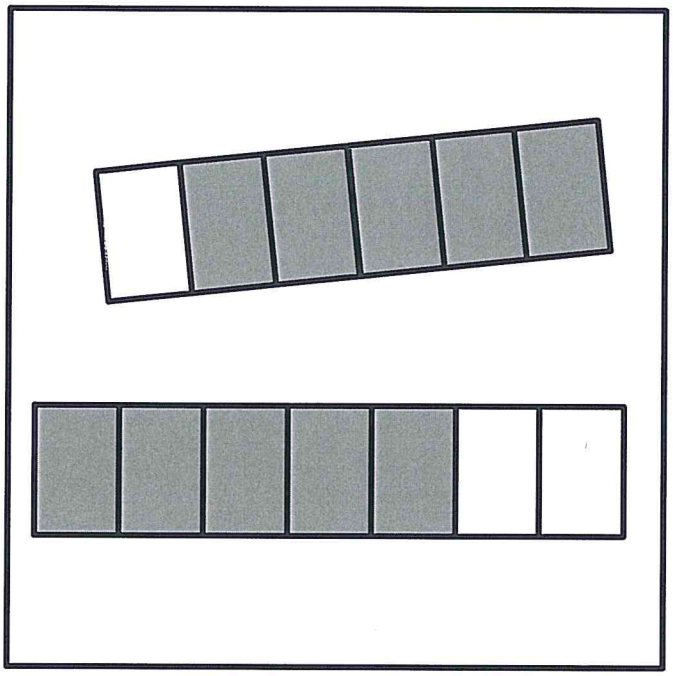

Circle the stick that is shorter than the other.

My _____ -stick is shorter than my _____ -stick.

My _____ -stick is longer than my _____ -stick.

On the back of your paper, draw a 7-stick.

Draw a stick that is longer than the 7-stick.

Draw a stick that is shorter than the 7-stick.

© 2015 Great Minds. eureka-math.org
GK-M3-TE-1.3.0-06.2015

This work is licensed under a Creative Commons Attribution-NonCommercial-ShareAlike 3.0 Unported License.

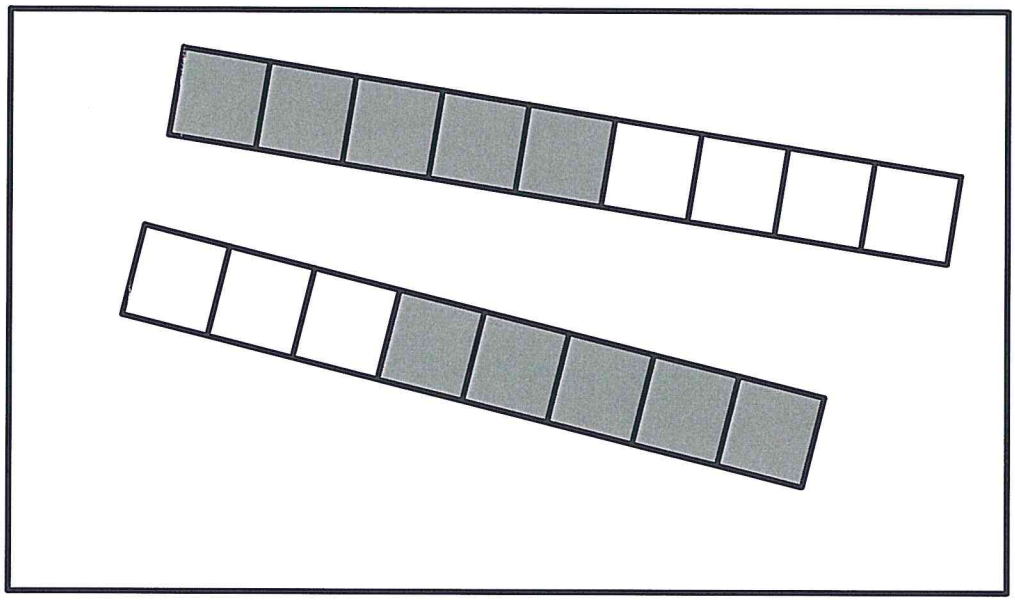

Circle the stick that is longer than the other.

My _____ -stick is shorter than my _____ -stick.

My _____ -stick is longer than my _____ -stick.

On the back of your paper, draw a stick that is between a 4- and a 6-stick.

Draw a stick that is longer than your new stick.

Draw a stick this is shorter than your new stick.

© 2015 Great Minds. eureka-math.org
GK-M3-TE-1.3.0-06.2015

This work is licensed under a Creative Commons Attribution-NonCommercial-ShareAlike 3.0 Unported License.

Name _____ Date _____

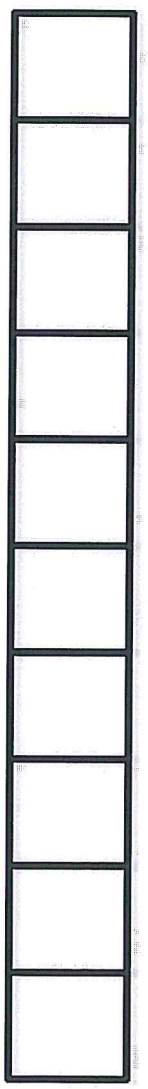

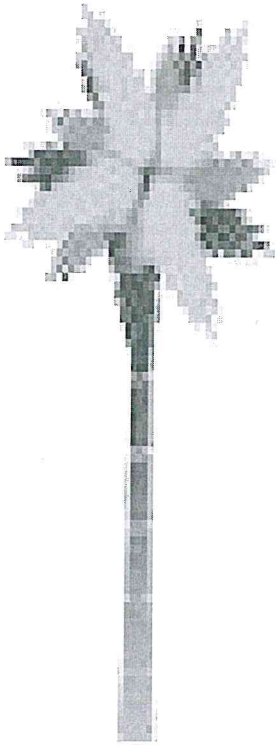

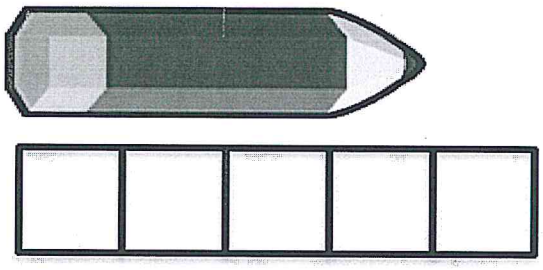

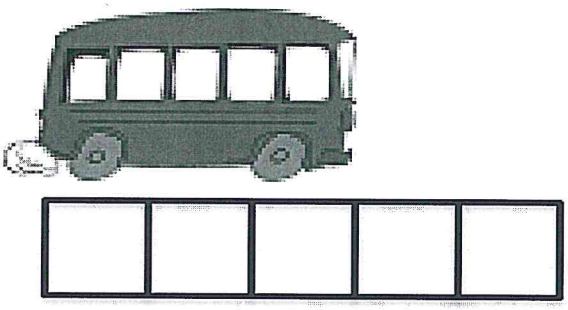

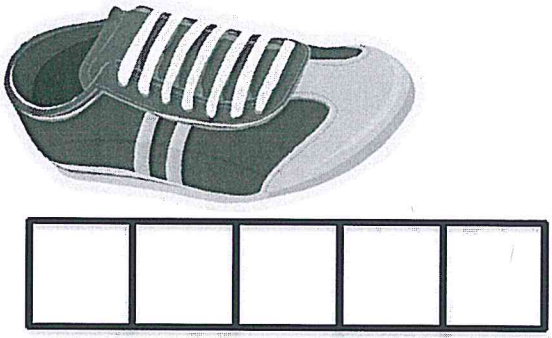

Color the cubes to show the length of the object.

© 2015 Great Minds. eureka-math.org
GK-M3-TE-1.3.0-06.2015

This work is licensed under a Creative Commons Attribution-NonCommercial-ShareAlike 3.0 Unported License.

Name _____ Date _____

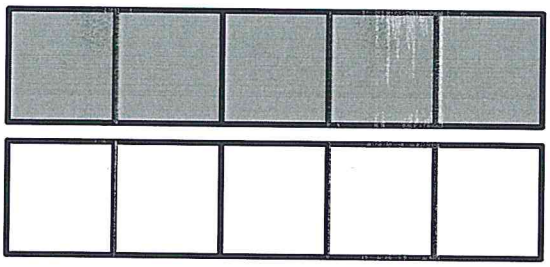

These boxes represent cubes.

Color 2 cubes green. Color 3 cubes blue.

Together, my green 2-stick and blue 3-stick are the same length as 5 cubes.

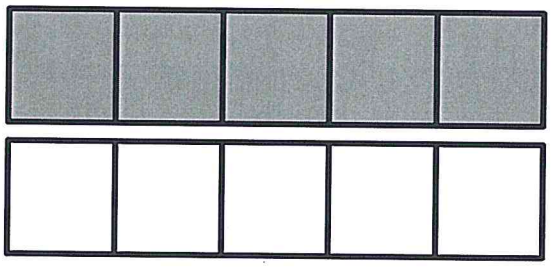

Color 3 cubes blue. Color 2 cubes green.

Together, my blue 3-stick and green 2-stick are the same length as ____ cubes.

© 2015 Great Minds. eureka-math.org
GK-M3-TE-1.3.0-06.2015

This work is licensed under a Creative Commons Attribution-NonCommercial-ShareAlike 3.0 Unported License.

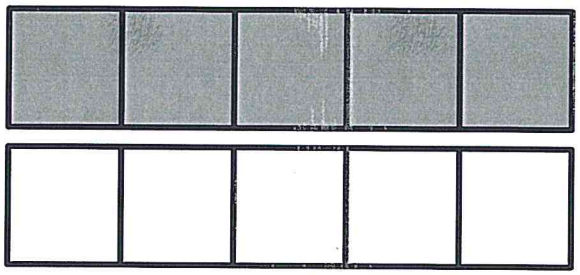

Color 1 cube green. Color 4 cubes blue.

How many did you color? _____

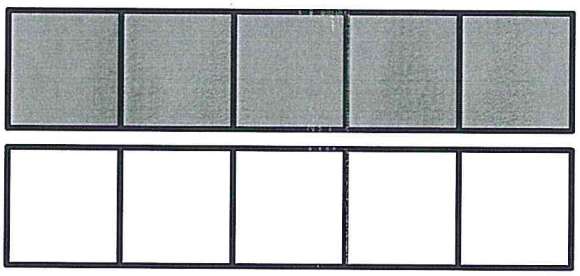

Color 4 cubes green. Color 1 cube blue.

How many did you color? _____

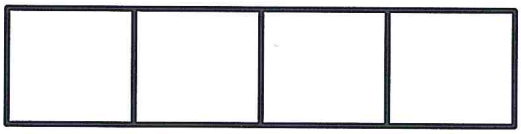

Color 2 cubes yellow. Color 2 cubes blue.

Together, my 2 yellow and 2 blue are the same as _____.

© 2015 Great Minds. eureka-math.org
GK-M3-TE-1.3.0-06.2015

This work is licensed under a Creative Commons Attribution-NonCommercial-ShareAlike 3.0 Unported License.

☆ — Must Do O — Optional

Name _____ Date _____

Draw an object that would be lighter than the one in the picture.

☆ 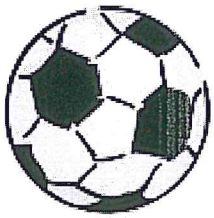

☆ 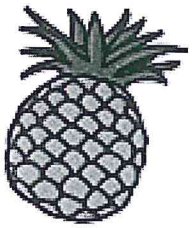

O 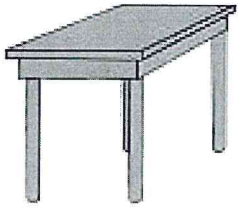

O 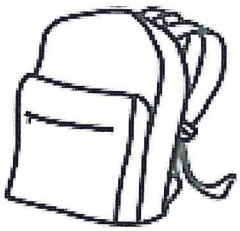

© 2015 Great Minds. eureka-math.org
GK-M3-TE-1.3.0-06.2015

This work is licensed under a Creative Commons Attribution-NonCommercial-ShareAlike 3.0 Unported License.

Name _____ Date _____

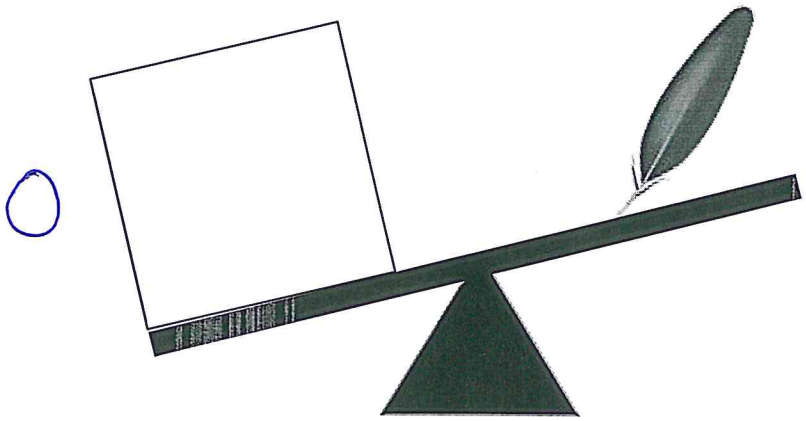

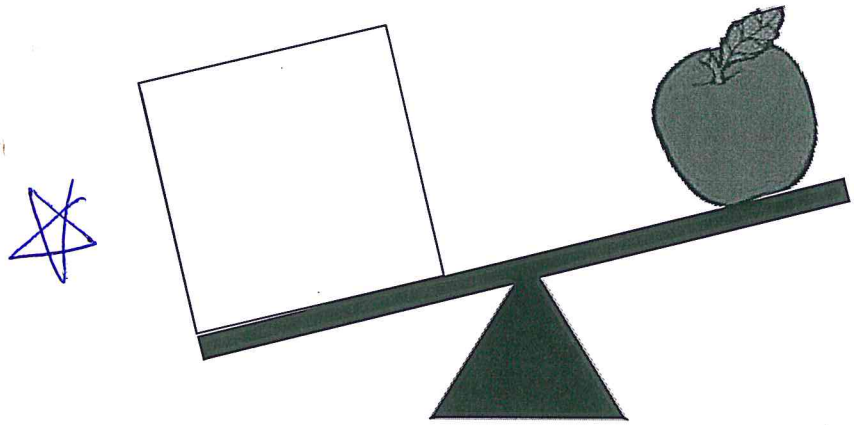

Draw something inside the box that is heavier than the object on the balance.

© 2015 Great Minds. eureka-math.org
GK-M3-TE-1.3.0-06.2015

This work is licensed under a Creative Commons Attribution-NonCommercial-ShareAlike 3.0 Unported License.

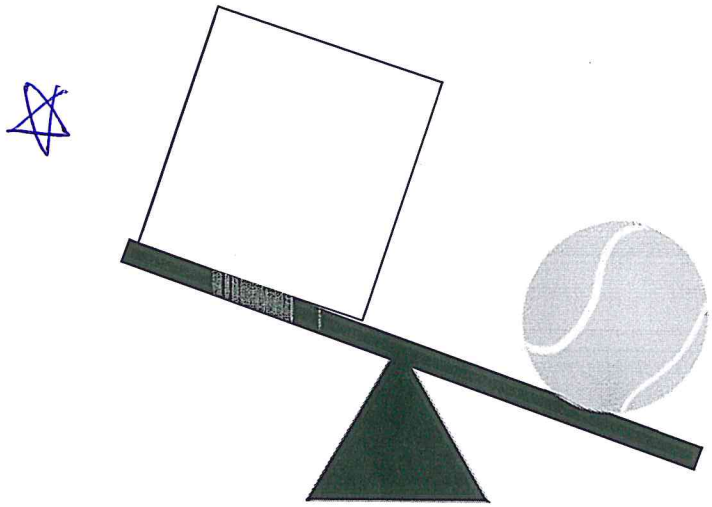

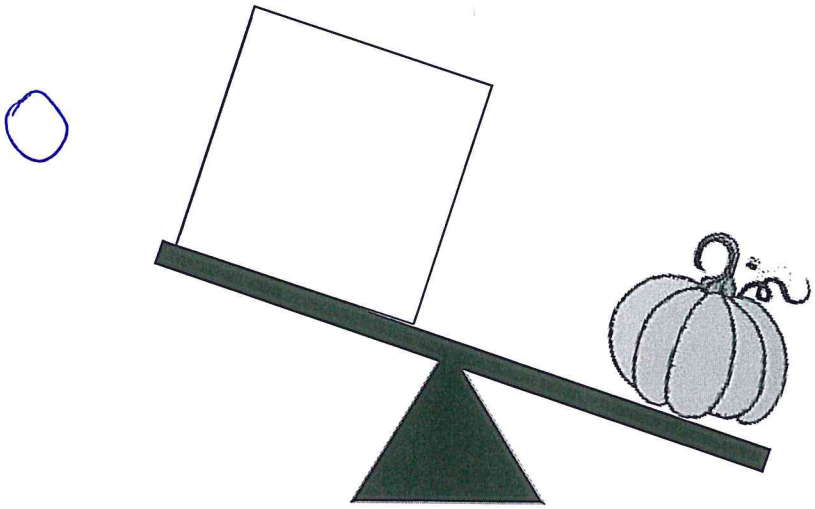

Draw something lighter than the object on the balance.

© 2015 Great Minds. eureka-math.org
GK-M3-TE-1.3.0-06.2015

This work is licensed under a Creative Commons Attribution-NonCommercial-ShareAlike 3.0 Unported License.

Name _____ Date _____

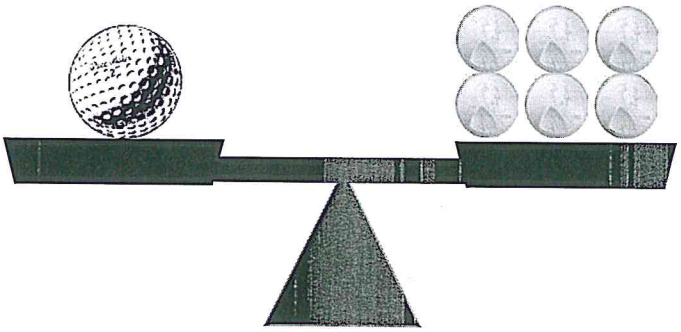

The golf ball is as heavy as _____ pennies.

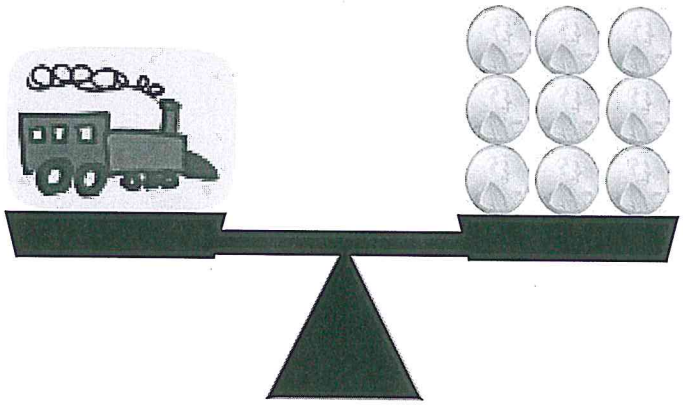

The toy train is as heavy as _____ pennies.

© 2015 Great Minds. eureka-math.org
GK-M3-TE-1.3.0-06.2015

This work is licensed under a Creative Commons Attribution-NonCommercial-ShareAlike 3.0 Unported License.

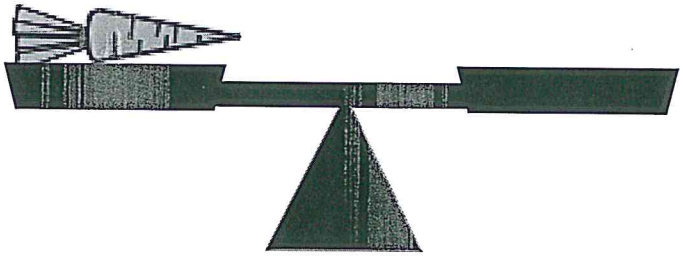

Draw in the pennies so the carrot is as heavy as 5 pennies.

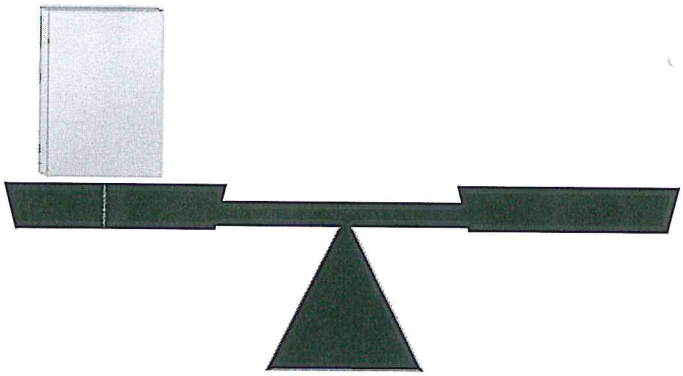

Draw in the pennies so the book is as heavy as 10 pennies.

~~On the back of your paper, draw a balance scale with an object. Write how many pennies you think the object would weigh. If you can, bring in the object tomorrow. We will weigh it to see if it weighs as many pennies as you thought.~~

© 2015 Great Minds. eureka-math.org
GK-M3-TE-1.3.0-06.2015

This work is licensed under a Creative Commons Attribution-NonCommercial-ShareAlike 3.0 Unported License.

Name _____ Date _____

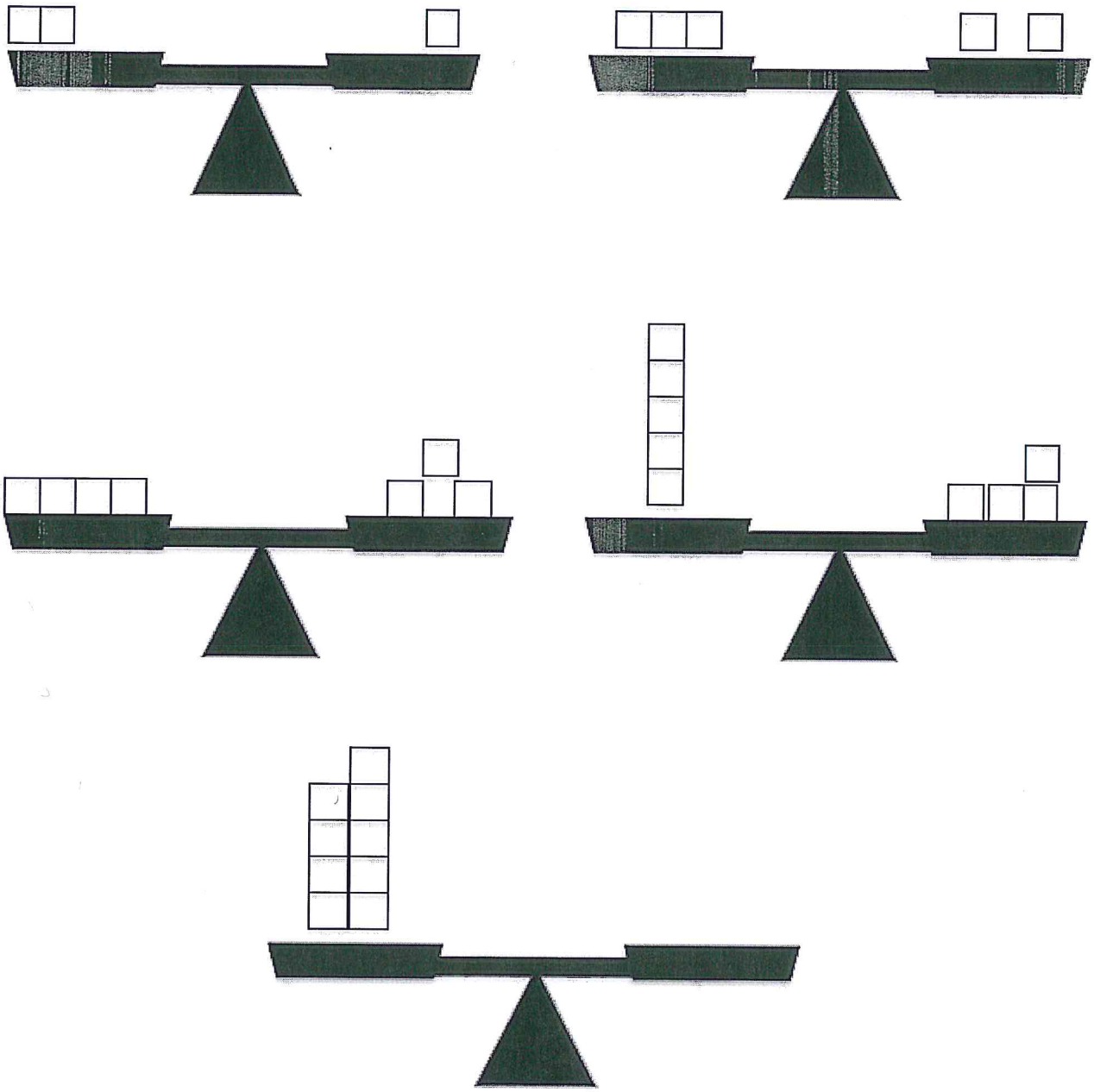

Draw linking cubes so each side weighs the same.

© 2015 Great Minds. eureka-math.org
GK-M3-TE-1.3.0-06.2015

This work is licensed under a Creative Commons Attribution-NonCommercial-ShareAlike 3.0 Unported License.