《中文笔笔顺》 Homework Due 10/18

来自 朗朗中文-快乐识字卡
www.yes-chinese.com

① Complete HW Packet
② Read Chinese Reading Book 3 times (Unit 1, 2 Greeting, Unit 3)
③ Moby Max (30 min) & iChinese Reader (3-5 books)

姓名：_____

边写边读笔划名称和字音

坐 坐 坐 坐 坐 坐 坐 zuò sit

1 2 3 4 5 6 7

坐 坐 坐

坐 坐 坐

坐 坐 坐

坐 坐 坐

坐 坐 坐

《中文笔笔顺》
来自 朗朗中文-快乐识字卡
www.yes-chinese.com

姓名：_____

边写边读笔划名称和字音

不 不 不 不 bú (bù) No.

1 2 3 4

不 不 不

不 不 不

不 不 不

不 不 不

不 不 不

《中文笔笔顺》

来自 朗朗中文-快乐识字卡

www.yes-chinese.com

姓名：_____

边写边读笔划名称和字音

在 在 在 在 在 在 zài at/on/in

1 2 3 4 5 6

在 在 在

在 在 在

在 在 在

在 在 在

在 在 在

《中文笔笔顺》
来自 朗朗中文-快乐识字卡
www.yes-chinese.com

姓名：_____

边写边读笔划名称和字音

里 里 里 里 里 里 里 lǐ (inside ...)

1 2 3 4 5 6 7

里 里 里

里 里 里

里 里 里

里 里 里

里 里 里

☆ — Must Do O – Optional

Name _____ Date _____

☆ Draw one more square. Color all the squares, and write how many.

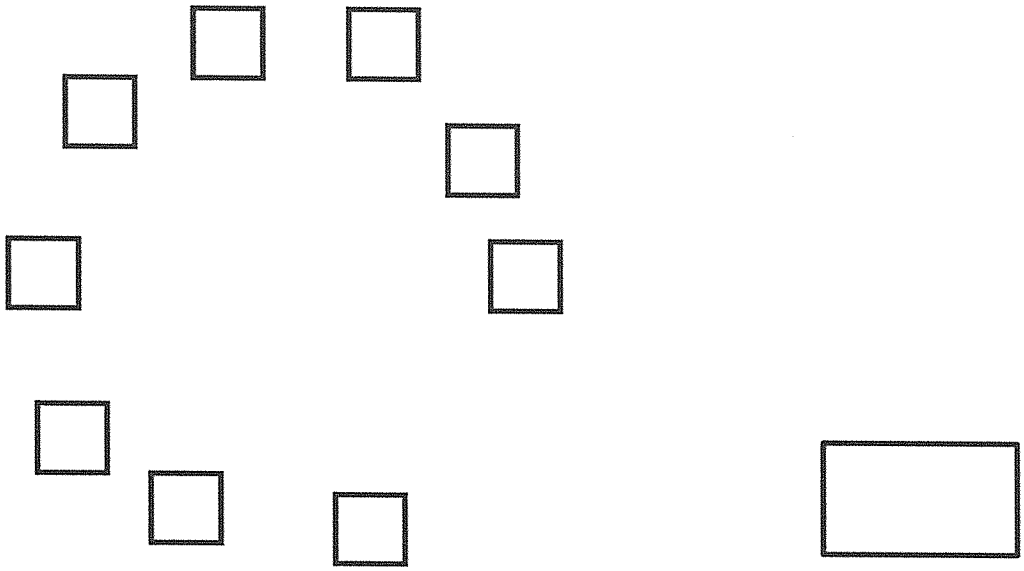

O Draw one more cloud. Color all the clouds, and write how many.

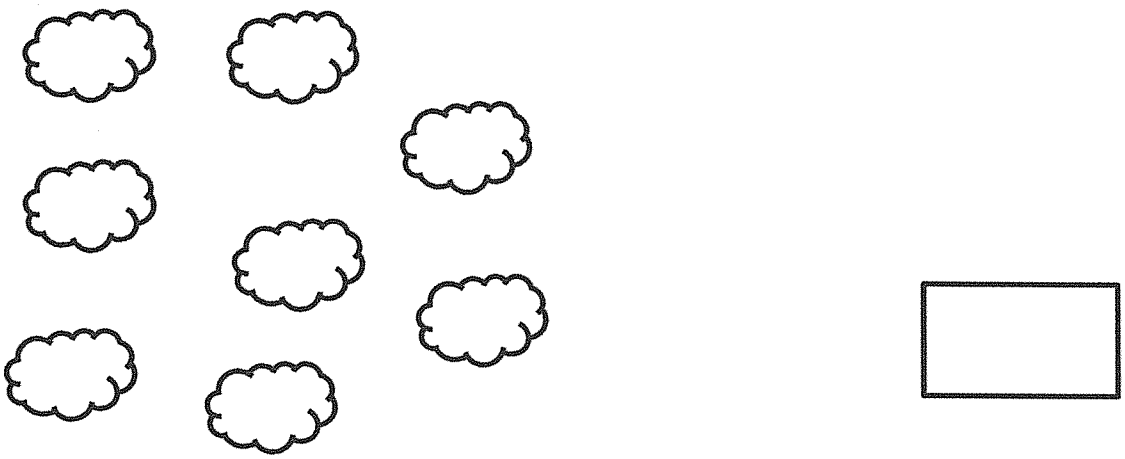

© 2015 Great Minds. eureka-math.org
GK-M1-TE-1.3.0-06.2015

This work is licensed under a Creative Commons Attribution-NonCommercial-ShareAlike 3.0 Unported License.

Name _____ Date _____

Write the missing numbers.

___, 2, ___, ___, ___, 6, 7, ___, ___, 10

Draw X's or O's to show 1 more.

XX	X		XXXX X
OOOO O	OOO	OOOO OOO	O O O O

Tell someone a story about "1 more...and then 1 more." Draw a picture about your story.

© 2015 Great Minds. eureka-math.org
GK-M1-TE-1.3.0-06.2015

This work is licensed under a Creative Commons Attribution-NonCommercial-ShareAlike 3.0 Unported License.

Name _____ Date _____

Draw 1 more, and write how many in the box.

	How many?		How many?
	2		

_____

draw 1 more

© 2015 Great Minds. eureka-math.org
GK-M1-TE-1.3.0-06.2015

This work is licensed under a Creative Commons Attribution-NonCommercial-ShareAlike 3.0 Unported License.

Name _____ Date _____

Cross 1 out, and write how many in the box.

	How many?		How many?

_____

draw 1 more

© 2015 Great Minds. eureka-math.org
GK-M1-TE-1.3.0-06.2015

This work is licensed under a Creative Commons Attribution-NonCommercial-ShareAlike 3.0 Unported License.

☆ — Must Do O — Optional

Name _____ Date _____

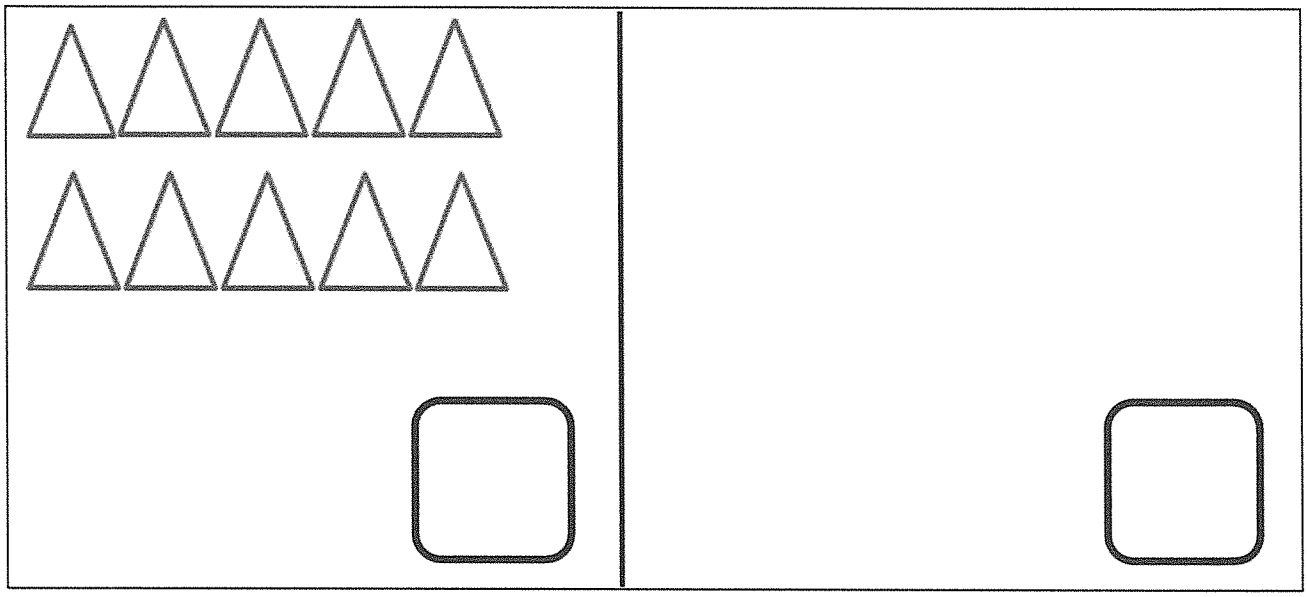

☆ Count and color the triangles. Draw a group of triangles that is 1 less. Write how many you drew.

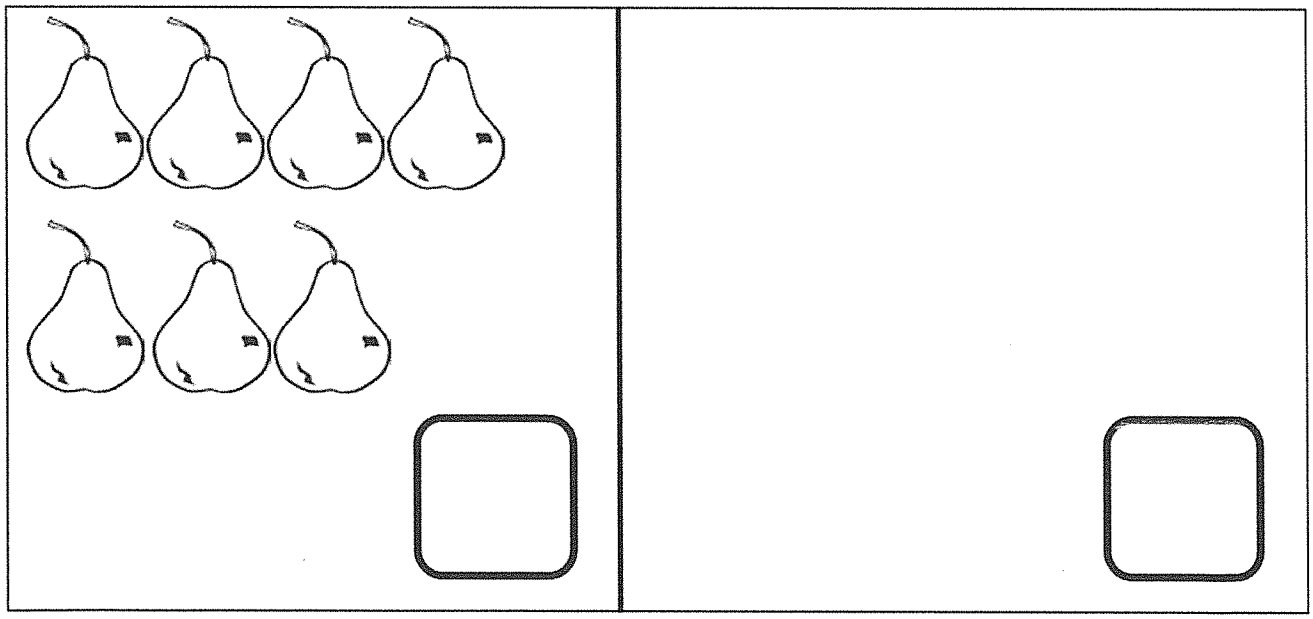

O Count and color the pears. Draw a group of pears that is 1 less. Write how many you drew.

© 2015 Great Minds. eureka-math.org
GK-M1-TE-1.3.0-06.2015

This work is licensed under a Creative Commons Attribution-NonCommercial-ShareAlike 3.0 Unported License.

Name : _____ Score : _____

Teacher : _____ Date : _____

Count the Number of Objects

Write the Answer

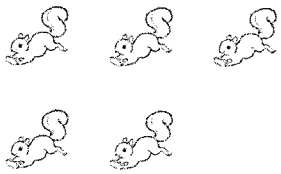

_____

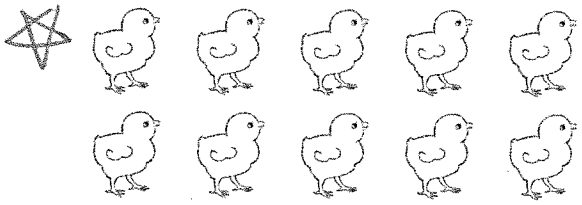

_____

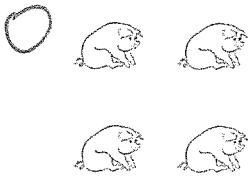

_____

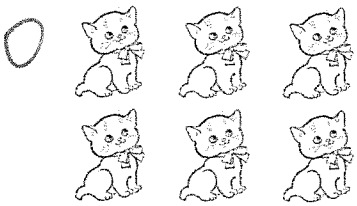

_____

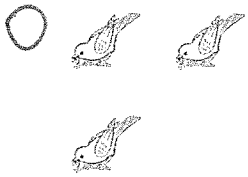

_____

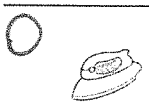

_____

Number Sense worksheet A

Name _____

Fill in the missing numbers.

1 2 3 4 5 ☐ 7 8 9 10

1 ☐ 3 4 5 6 7 8 9 10

1 2 3 4 5 6 7 8 9 ☐

1 2 3 ☐ 5 6 7 8 9 10

1 2 3 4 5 6 7 8 ☐ 10

☐ 2 3 4 5 6 7 8 9 10

1 2 3 4 5 6 ☐ 8 9 10

1 2 ☐ 4 5 6 7 8 9 10

1 2 3 4 ☐ 6 7 8 9 10

1 2 3 4 5 6 7 ☐ 9 10

Copyright ©2010 T. Smith Publishing. All rights reserved.

Number Sense worksheet B

Name _____

Fill in the missing numbers.

1 ☐ 3 4 5 6 7 8 9 10

1 2 3 4 5 ☐ 7 8 9 10

1 2 3 4 5 6 ☐ 8 9 10

1 2 3 4 ☐ 6 7 8 9 10

☐ 2 3 4 5 6 7 8 9 10

1 2 3 4 5 6 7 ☐ 9 10

1 2 ☐ 4 5 6 7 8 9 10

1 2 3 4 5 6 7 8 9 ☐

1 2 3 ☐ 5 6 7 8 9 10

1 2 3 4 5 6 7 8 ☐ 10

Copyright ©2010 T. Smith Publishing. All rights reserved.

Name : _____ Score : _____

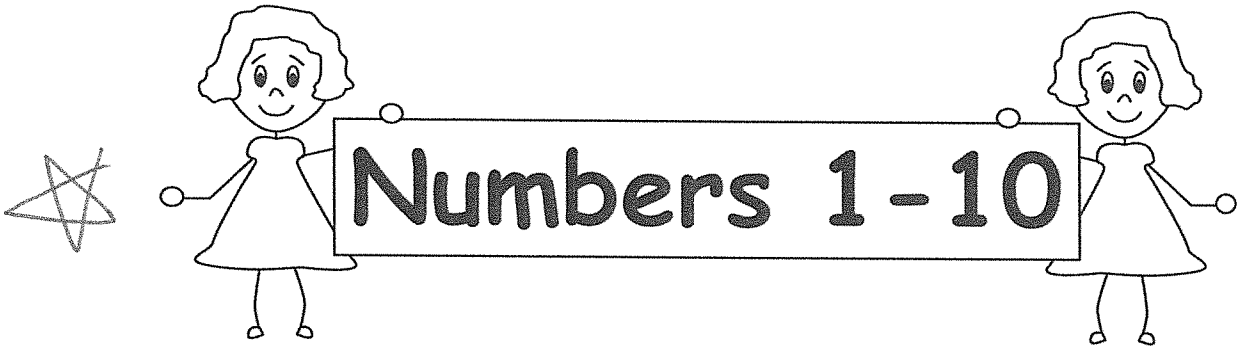

Fill in the missing number

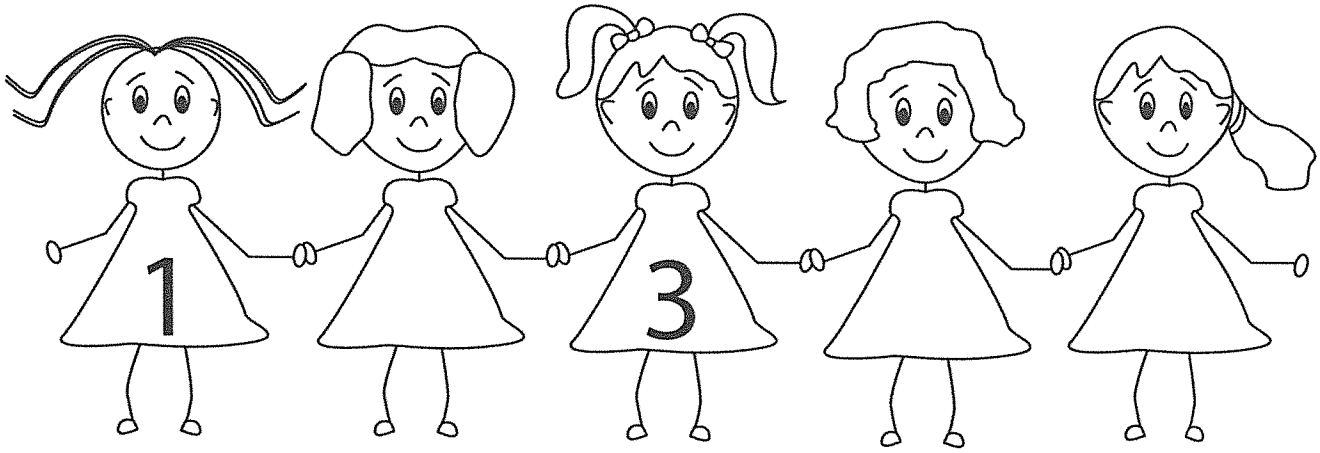

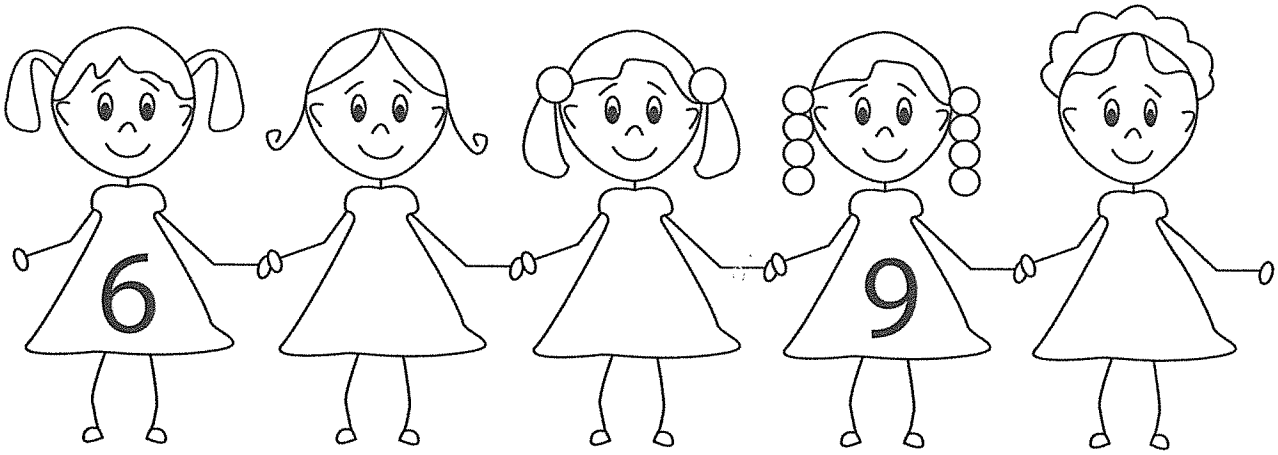

Before and After Numbers

填写前一个和后一个数字

Write the numbers that come before and after.

	6	7	8
		3	
		9	
		6	
		7	
		8	
		2	
		4	
		6	
		5	

Copyright © 2015 www.worksheetfun.com All rights reserved

Student Name: _____ Score:

Missing Numerals

Write the missing numerals below the number line.

1)

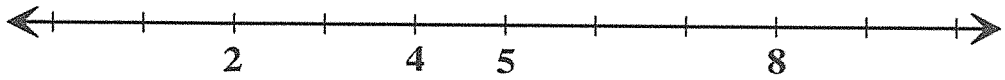

2)

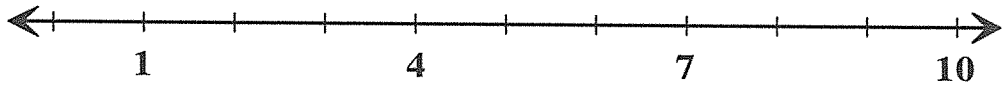

3)

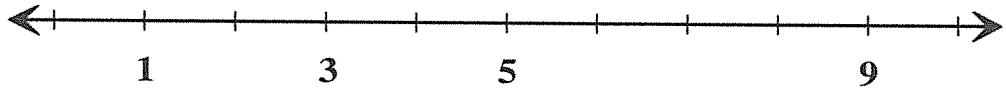

4)

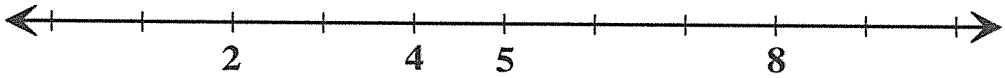

5)

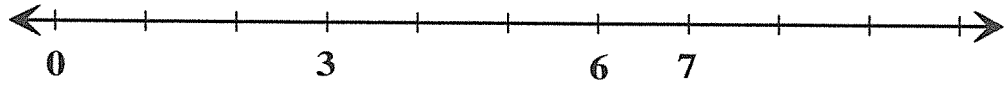

Name : _____ Score : _____

Count & Compare

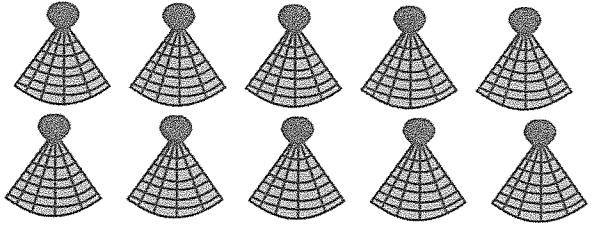

How many ? _____

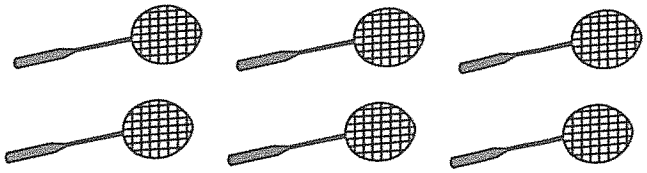

How many ? _____

Tick the picture that is more.

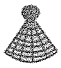

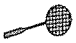

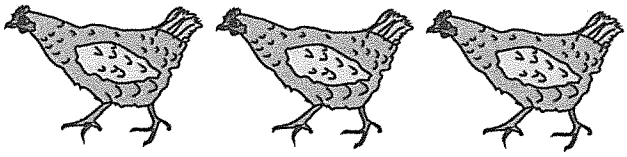

How many ? _____

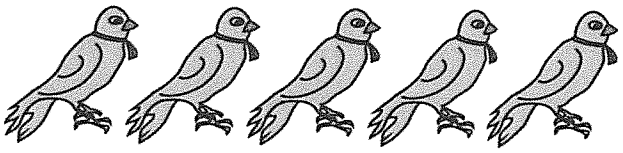

How many ? _____

Tick the picture that is fewer.

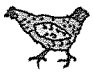

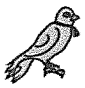

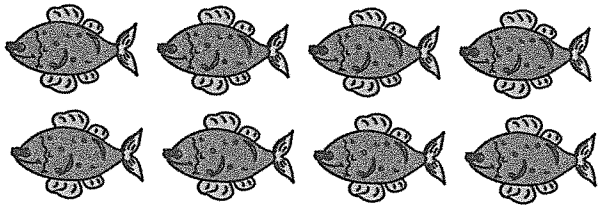

How many ? _____

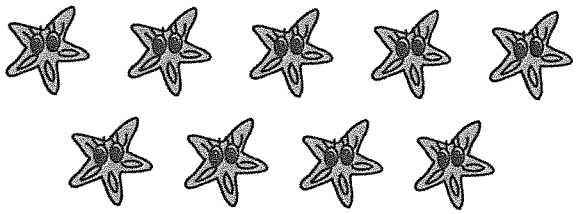

How many ? _____

Tick the picture that is more.

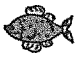

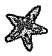

Name Date

ONE MORE SHEET 5

Circle the number that is **one more** than the number of objects.

1)	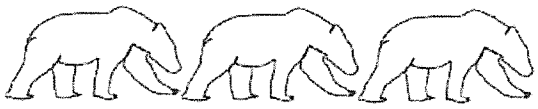	2	3	4
2)	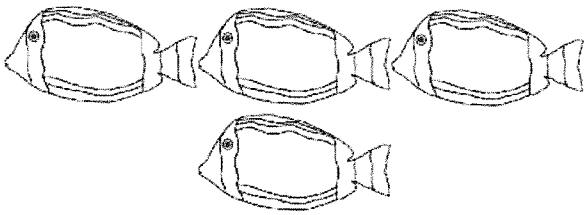	3	5	6
3)	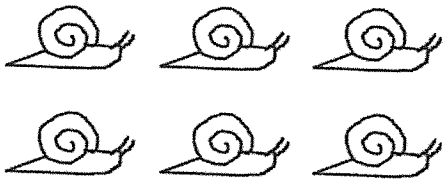	5	6	7
4)	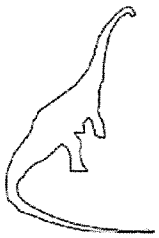	2	3	1
5)	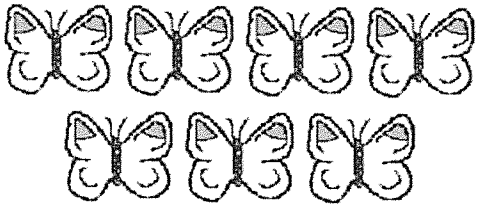	4	6	8

Free Math Sheets, Math Games and Math Help
MATH-SALAMANDERS.COM

Name Date

ONE MORE SHEET 3

Circle the picture in each row that is **one more** than the number.

☆	1)	3	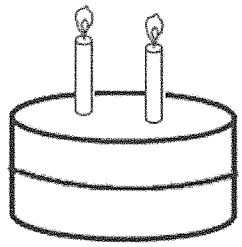	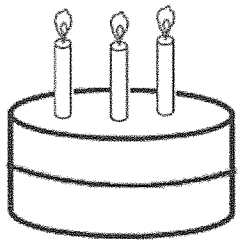	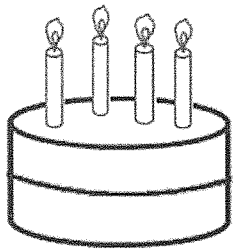
☆	2)	1	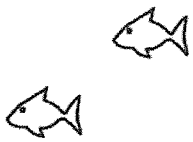	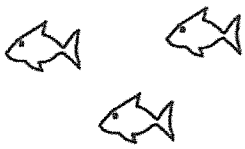	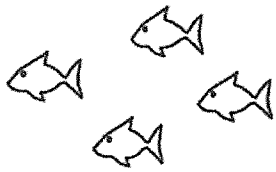
○	3)	4	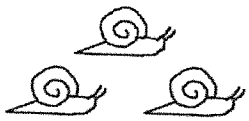	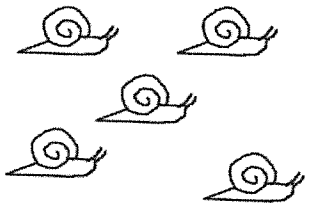	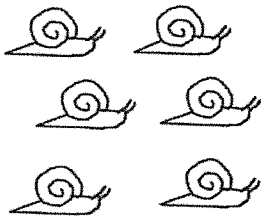
○	4)	2	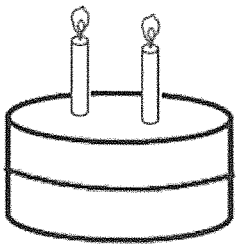	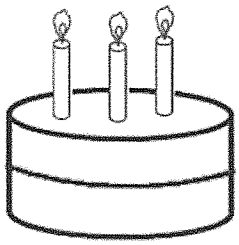	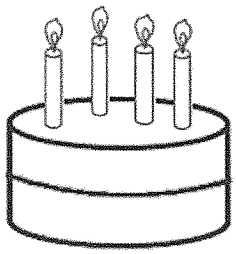
○	5)	5	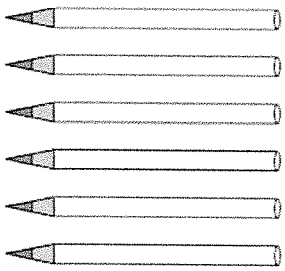	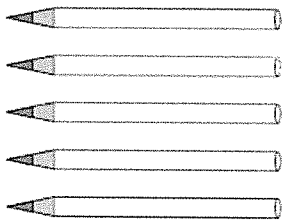	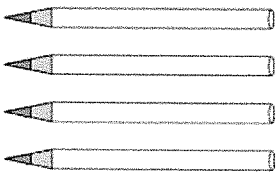

Free Math Sheets, Math Games and Math Help
MATH-SALAMANDERS.COM